Hvor stor er omkredsen?

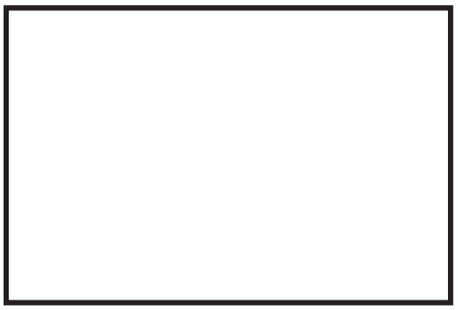

_____ = _____ cm

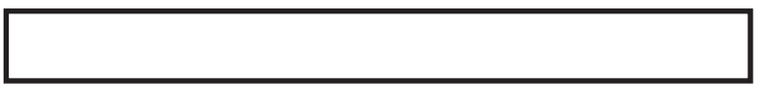

_____ = _____ cm

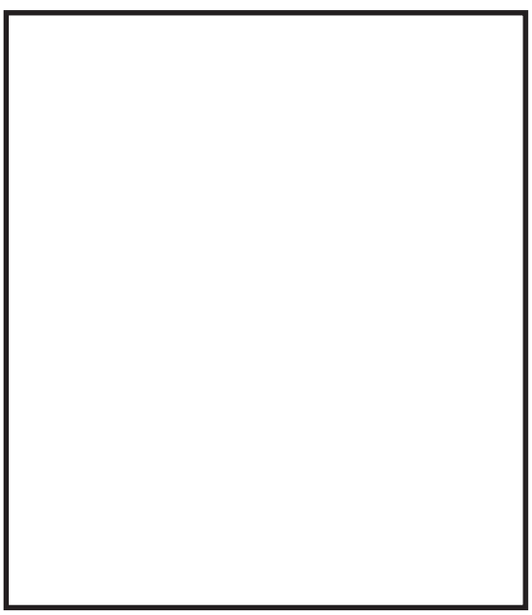

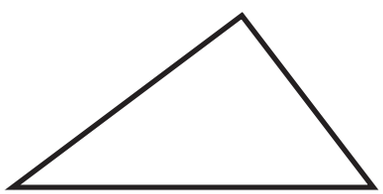

_____ = _____ cm

_____ = _____ cm

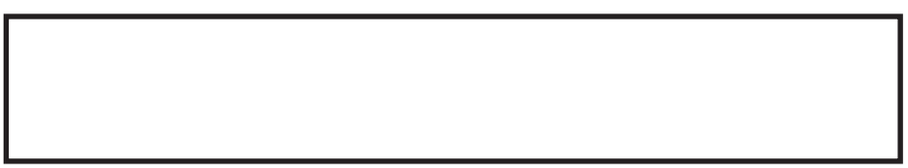

_____ = _____ cm

Kontext 1B · Kopimappe · Bestillingsnr.: 9024113 · © forlag Malling Beck

NAVN KLASSE

Hvor stor er omkredsen?

54

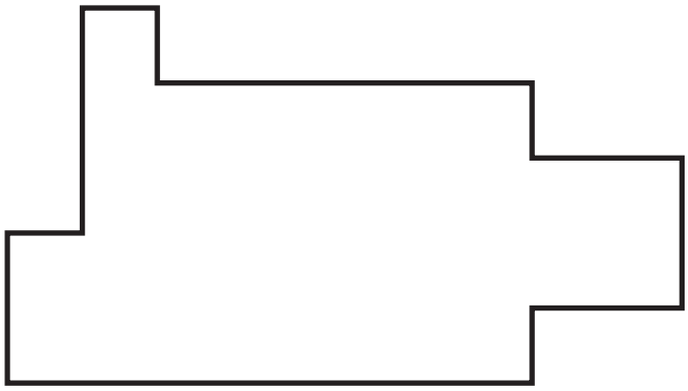

_____ = _____ cm

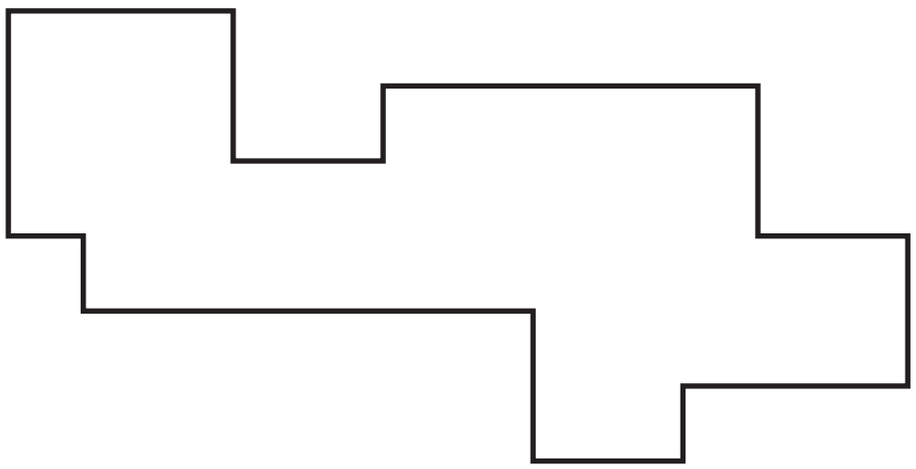

_____ = _____ cm

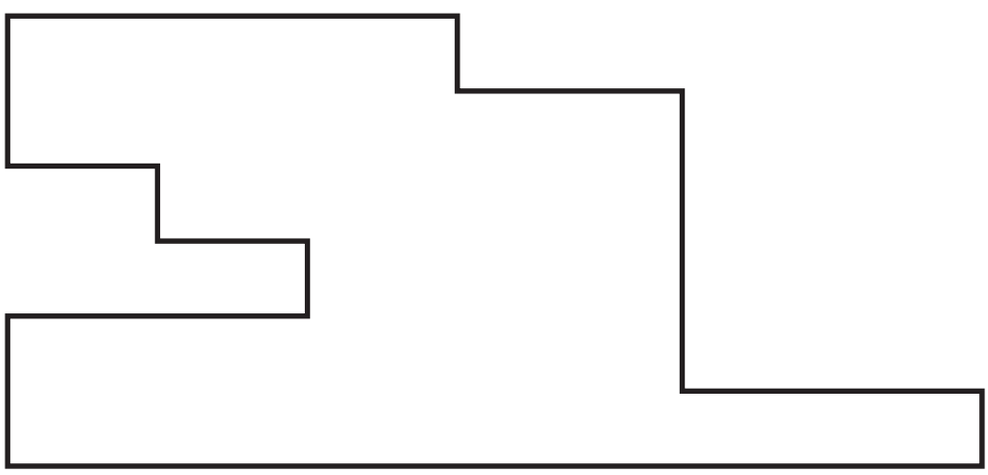

_____ = _____ cm

NAVN KLASSE

Kontext 1B · Kopimappe · Bestillingsnr.: 9024113 · © forlag Malling Beck

Flere gange rundt om

55

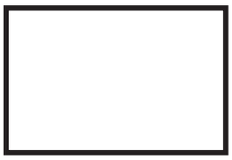

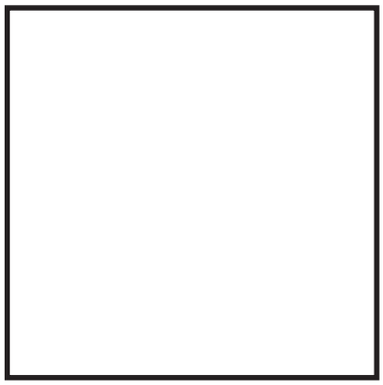

1 runde _____ cm

2 runder _____ cm

3 runder _____ cm

6 runder _____ cm

9 runder _____ cm

4 runder _____ cm

7 runder _____ cm

5 runder _____ cm

8 runder _____ cm

10 runder _____ cm

1 runde _____ cm

2 runder _____ cm

3 runder _____ cm

6 runder _____ cm

9 runder _____ cm

4 runder _____ cm

7 runder _____ cm

5 runder _____ cm

8 runder _____ cm

10 runder _____ cm

Kontext 1B · Kopimappe · Bestillingsnr.: 9024113 · © forlag Malling Beck

NAVN KLASSE

Tegn omkredsen 6 cm længere

56

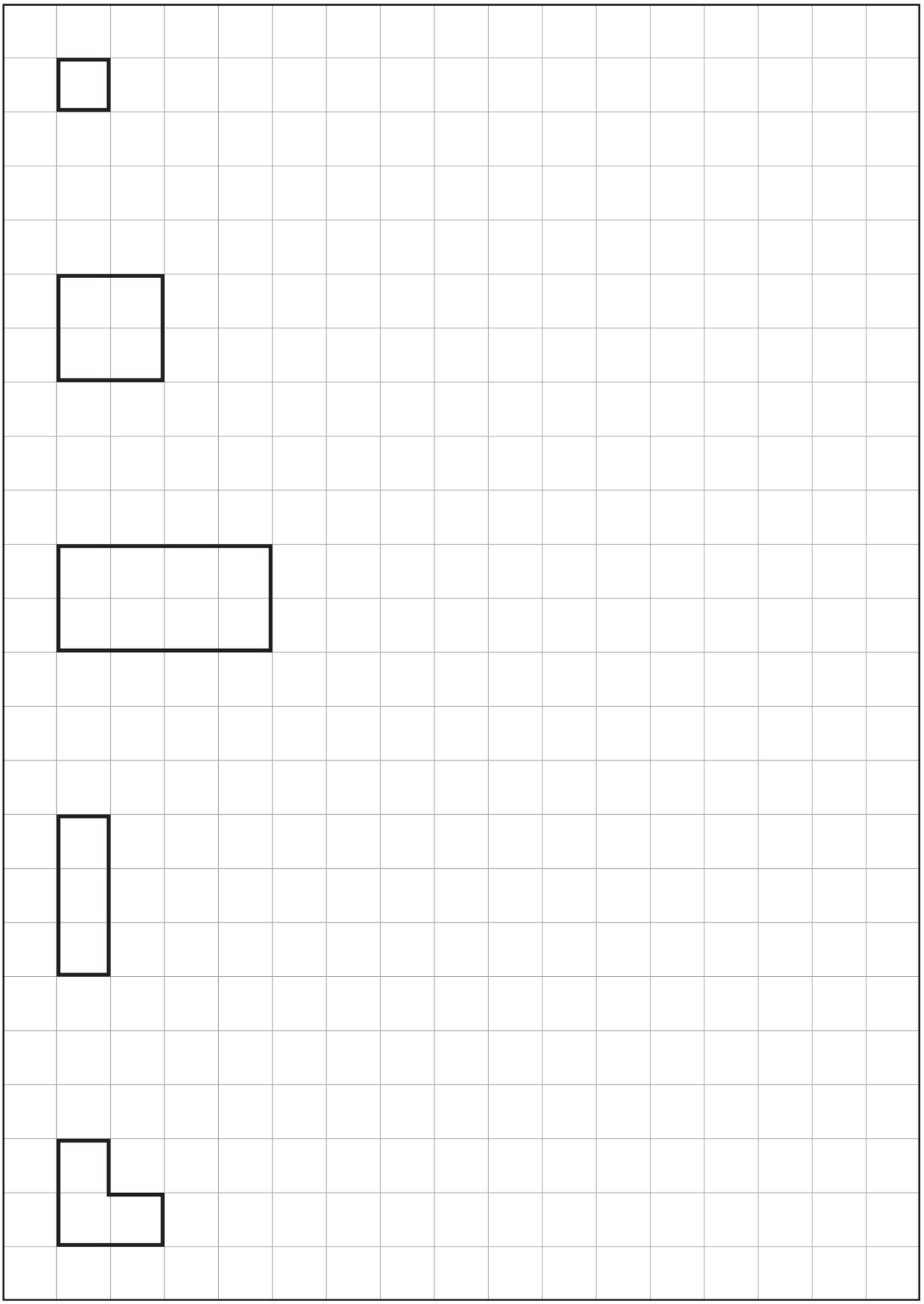

Kontext 1B · Kopimappe · Bestillingsnr.: 9024113 · © forlag Malling Beck

NAVN KLASSE

Tegn figurer

57

Tegn figurer med omkredsen 16 cm.

Tegn figurer med omkredsen 20 cm.

Kontext 1B · Kopimappe · Bestillingsnr.: 9024113 · © forlag Malling Beck

NAVN KLASSE