Sæt streg mellem g og kg

58

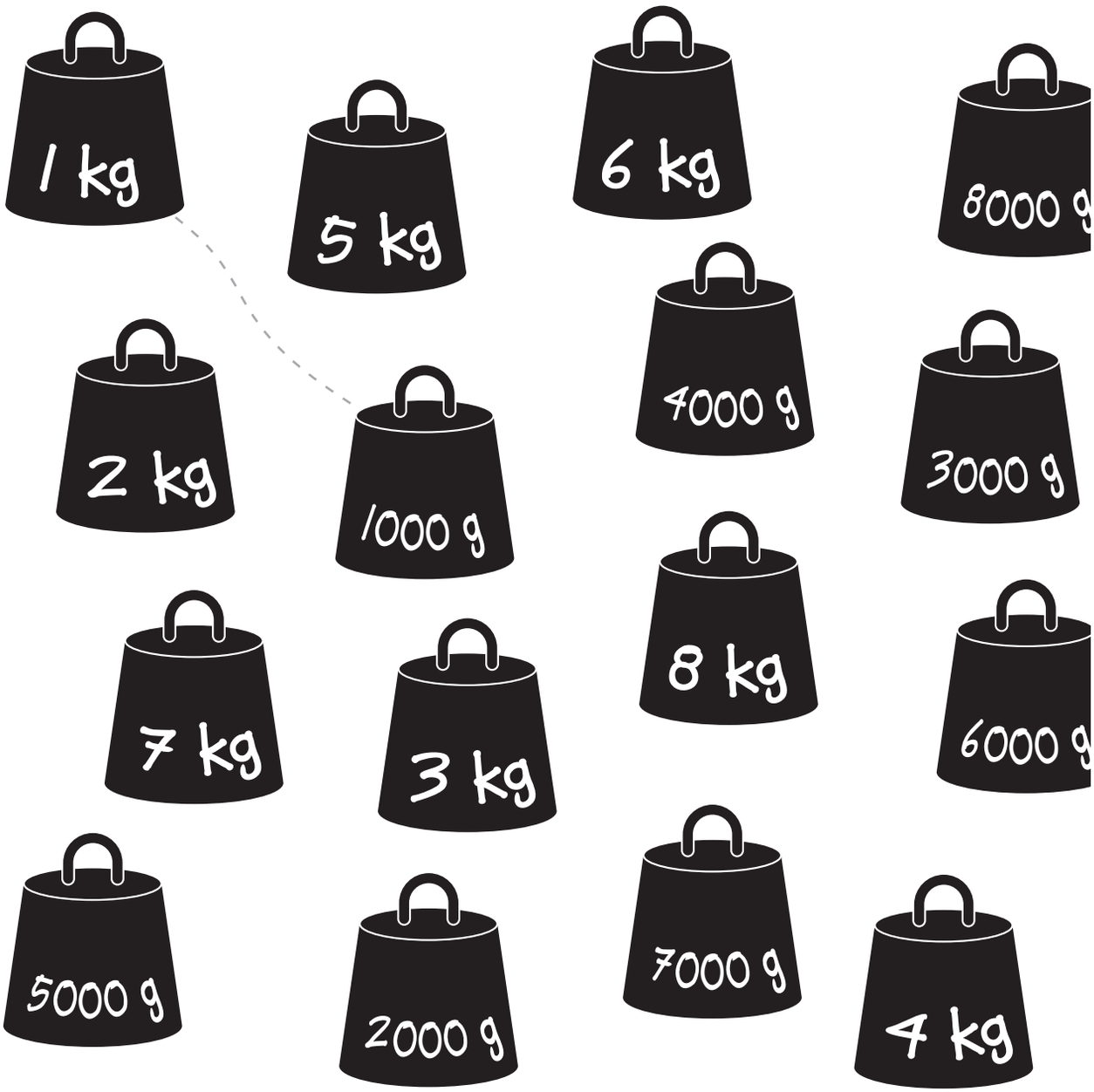

1 kg = 1000 g	kg = g
kg = g	kg = g
kg = g	kg = g
kg = g	kg = g

NAVN KLASSE

Kontext 1B · Kopimappe · Bestillingsnr.: 9024113 · © forlag Malling Beck

Sæt streg

59

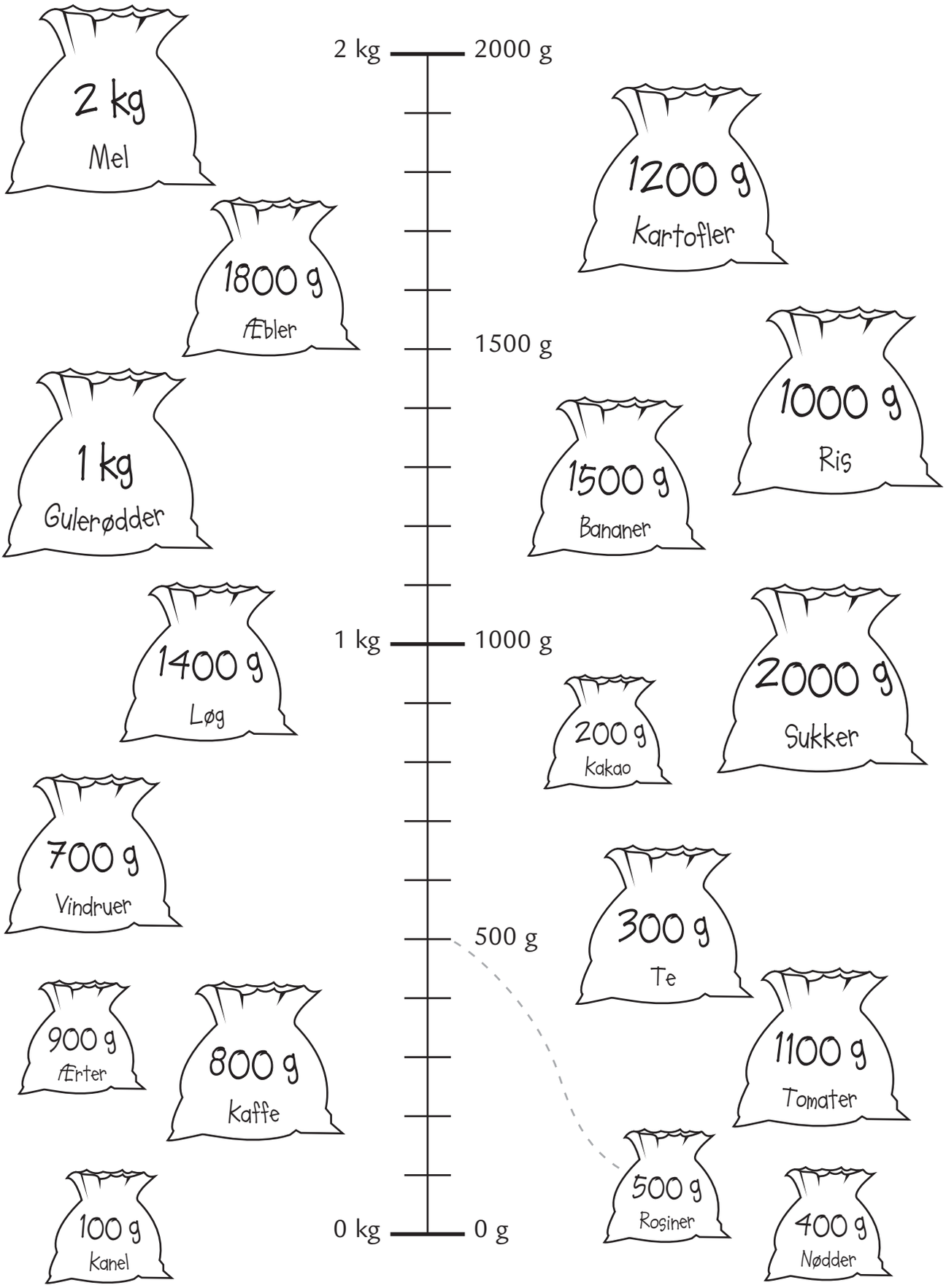

Kontext 1B · Kopimappe · Bestillingsnr.: 9024113 · © forlag Malling Beck

NAVN KLASSE

Skriv vægten

60

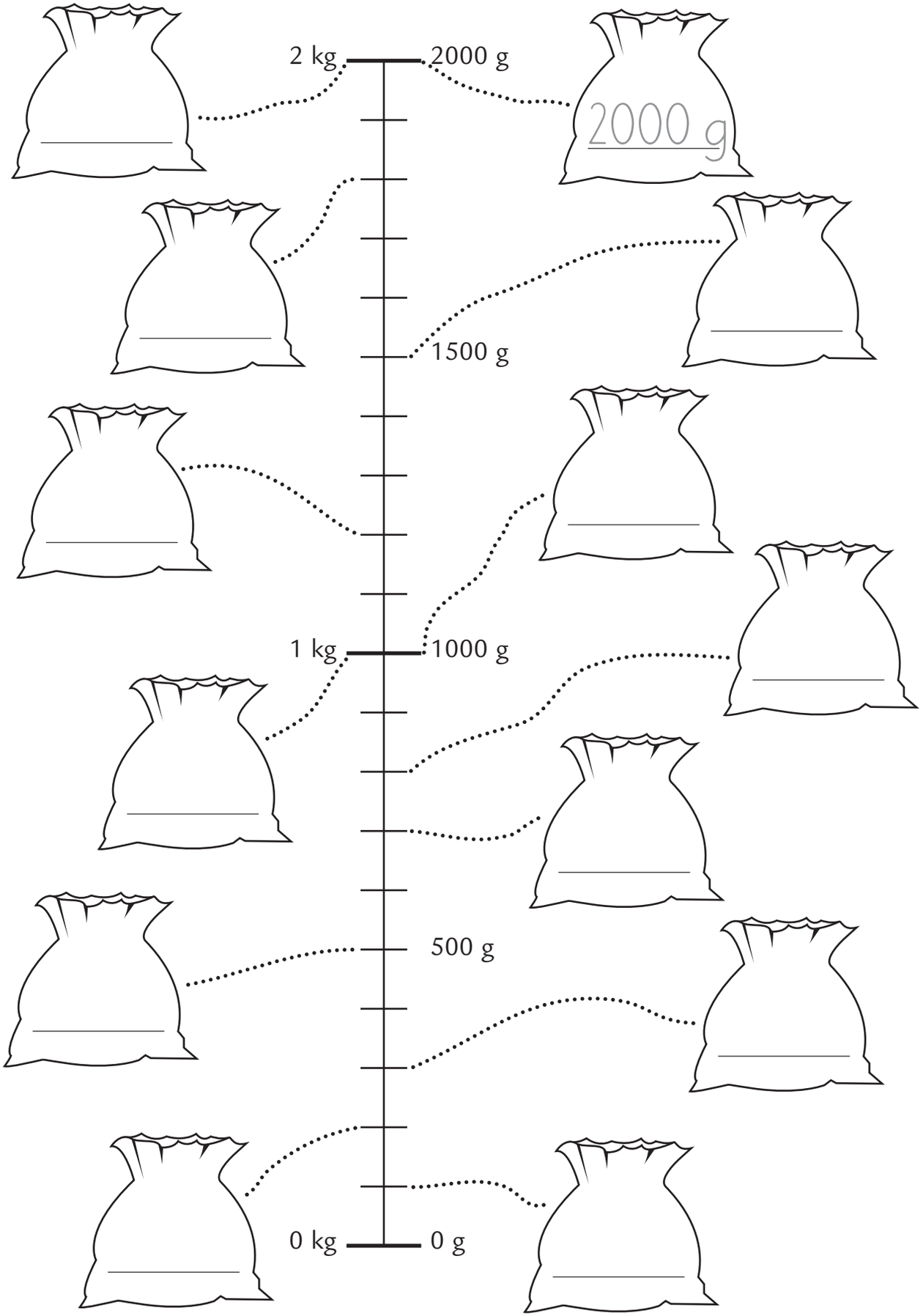

Kontext 1B · Kopimappe · Bestillingsnr.: 9024113 · © forlag Malling Beck

NAVN KLASSE

Vægt i alt

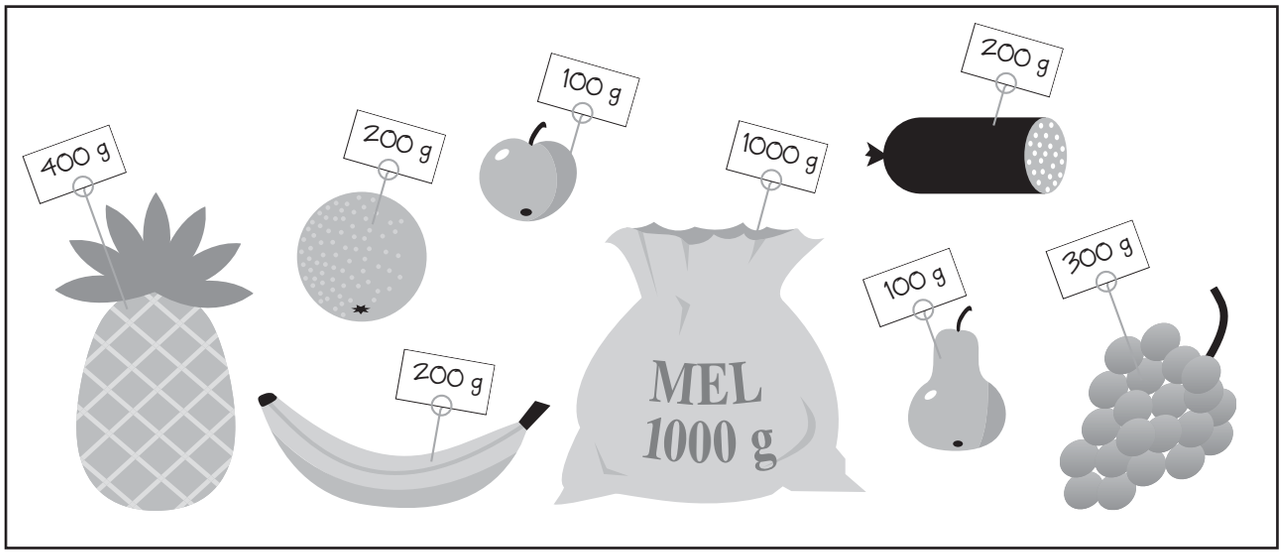

Tegn så der er 500 g.

500 g

500 g

Tegn så der er 1500 g.

1500 g

1500 g

Kontext 1B · Kopimappe · Bestillingsnr.: 9024113 · © forlag Malling Beck

NAVN KLASSE

Hvor mange gram i alt?

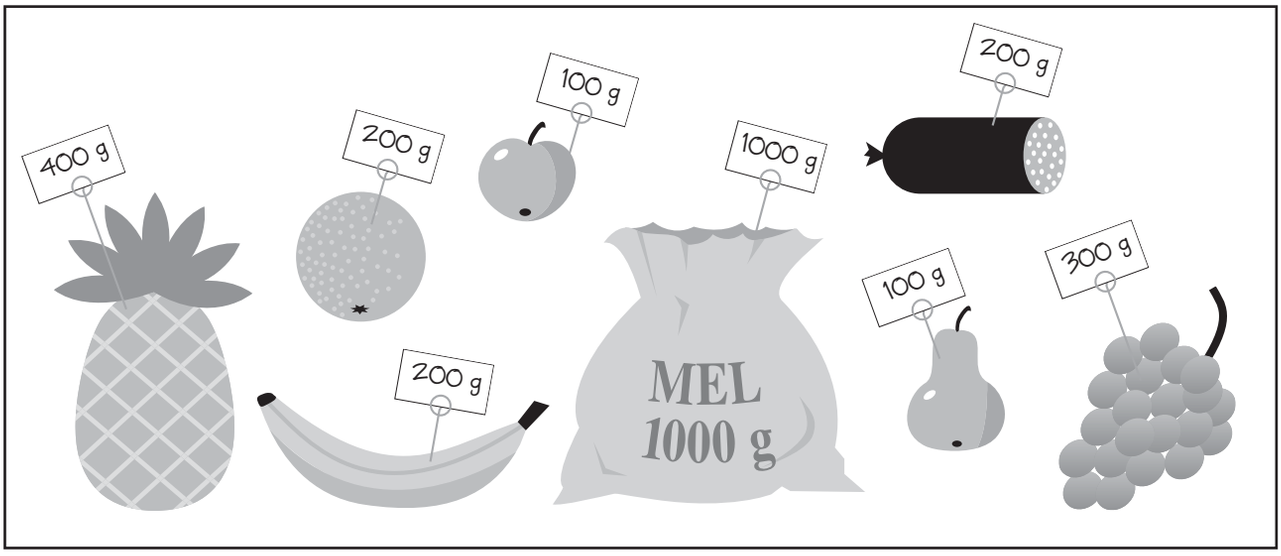

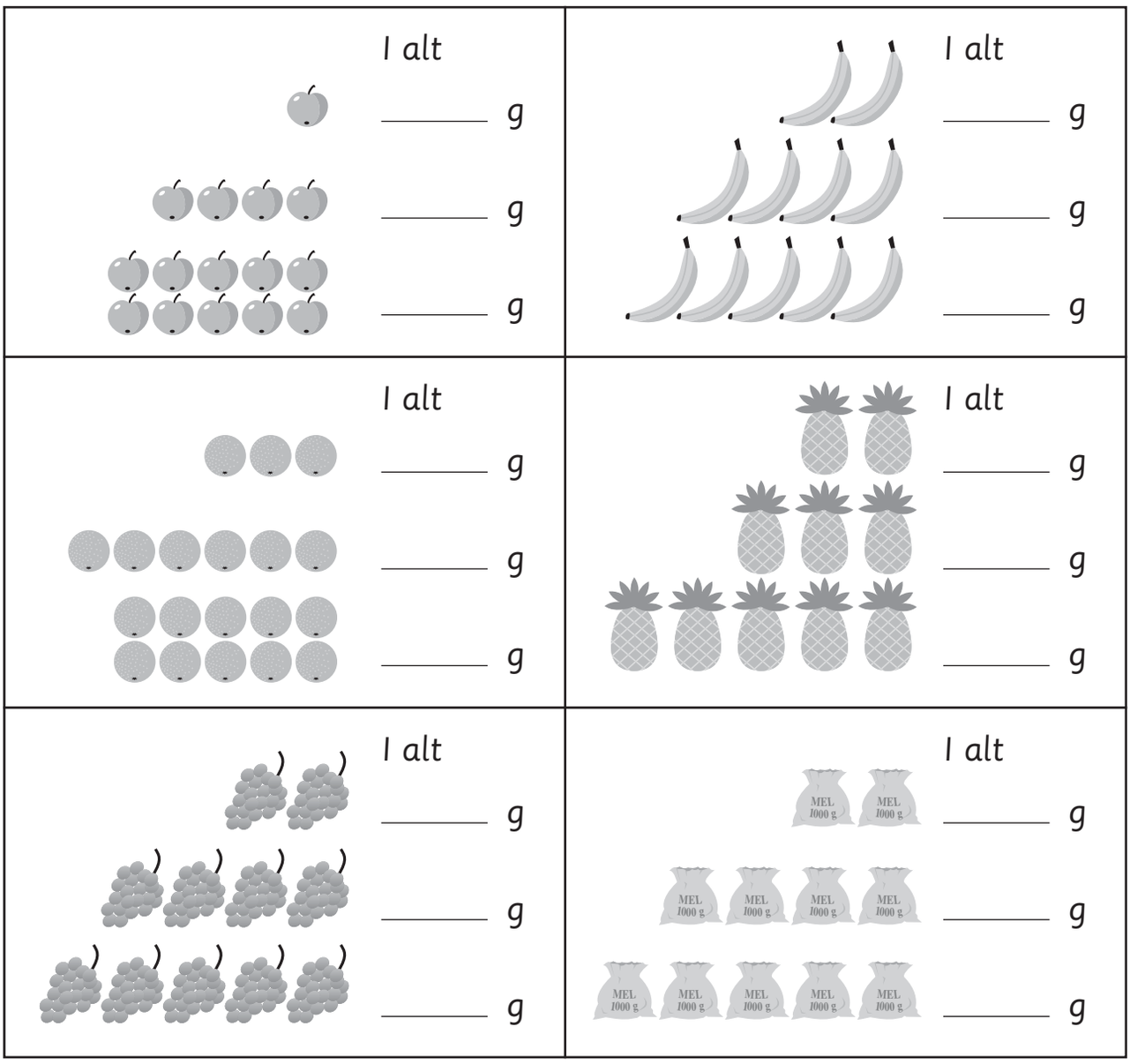

Kontext 1B · Kopimappe · Bestillingsnr.: 9024113 · © forlag Malling Beck