Ur

68

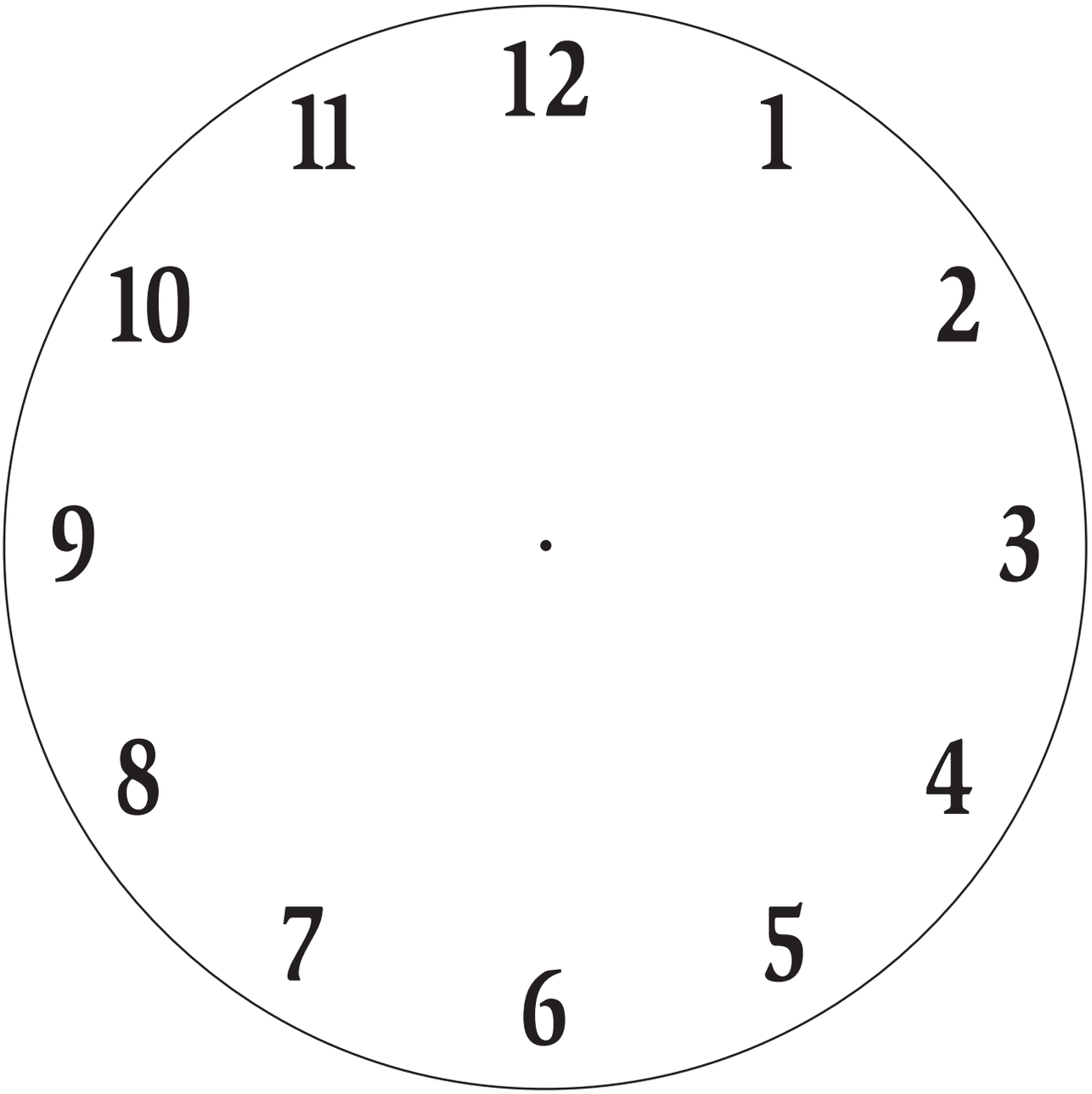

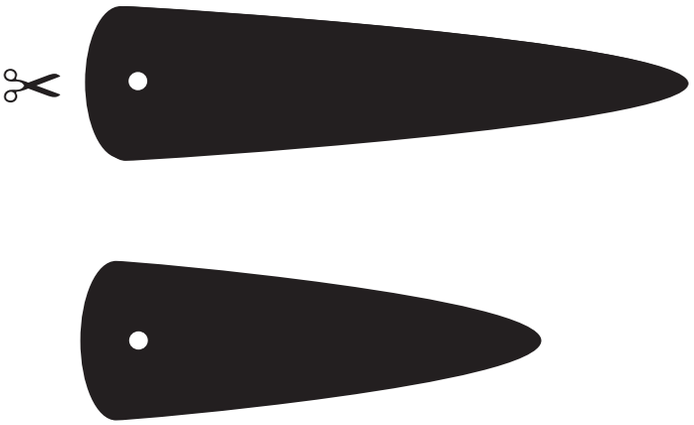

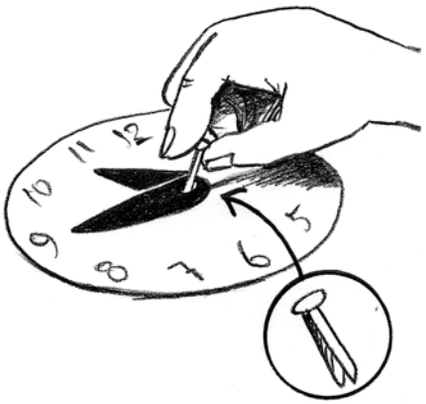

Kontext 1B · Kopimappe · Bestillingsnr.: 9024113 · © forlag Malling Beck

NAVN KLASSE

Sæt visere på urene

69

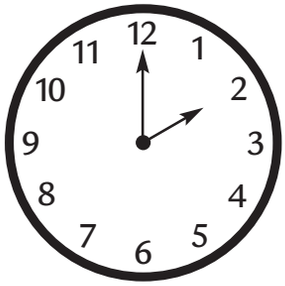

2.00

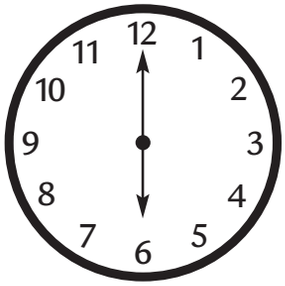

.

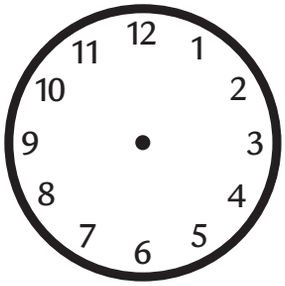

16.00

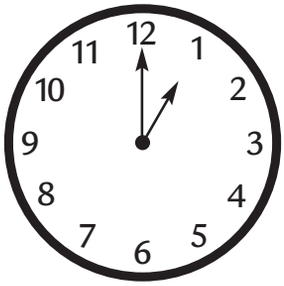

.

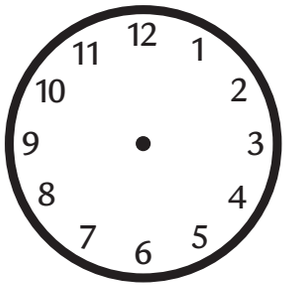

23.00

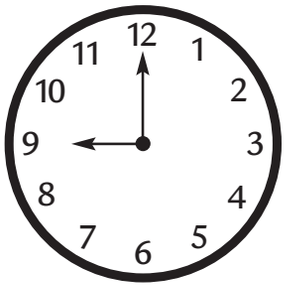

.

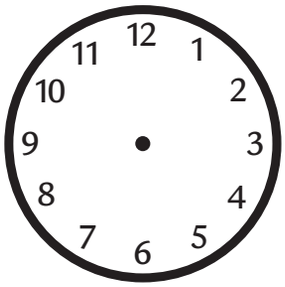

14.00

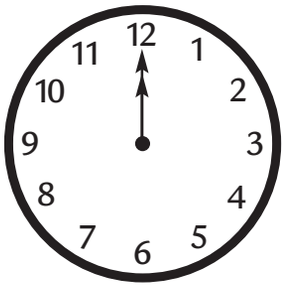

.

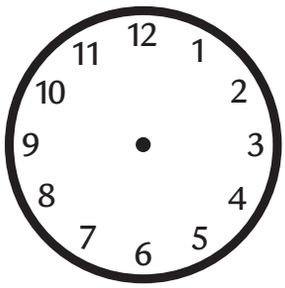

7.00

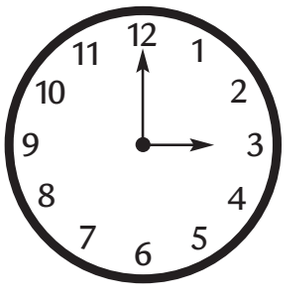

.

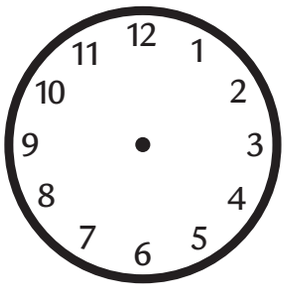

19.00

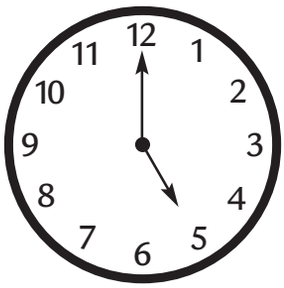

.

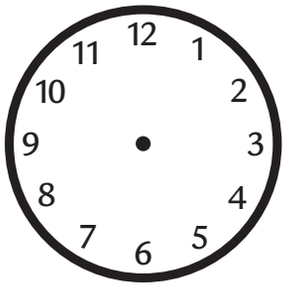

22.00

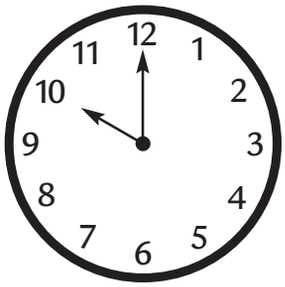

.

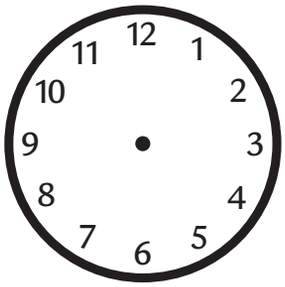

11.00

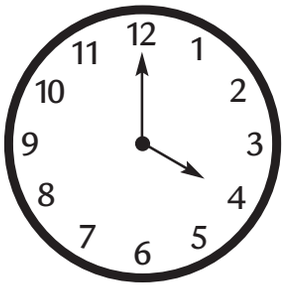

.

Kontext 1B · Kopimappe · Bestillingsnr.: 9024113 · © forlag Malling Beck

NAVN KLASSE

Skriv klokken og tegn

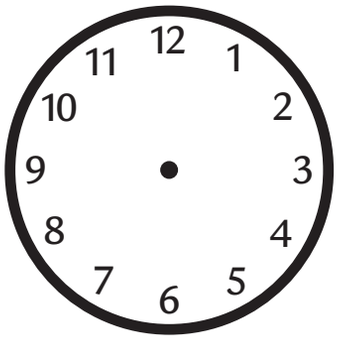

70

kl. _____

kl. _____

kl. _____

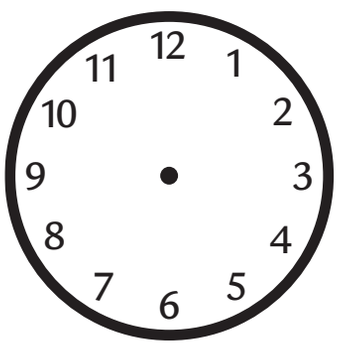

kl. _____

Kontext 1B · Kopimappe · Bestillingsnr.: 9024113 · © forlag Malling Beck

Sæt streg mellem urene

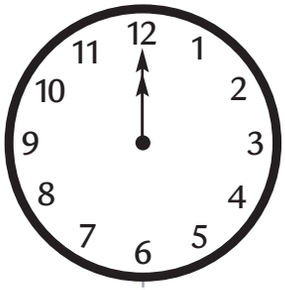

71

8.00

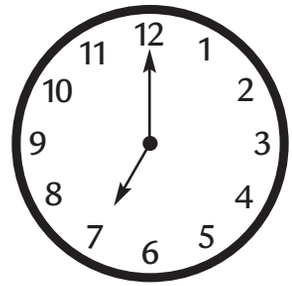

19.00

17.00

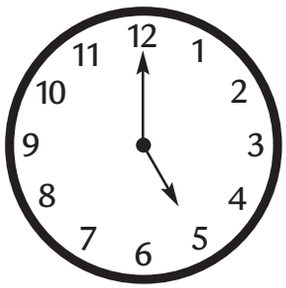

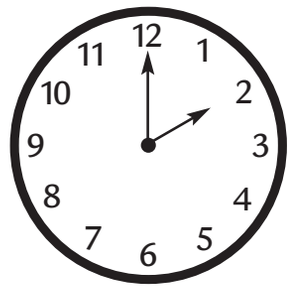

12.00

21.00

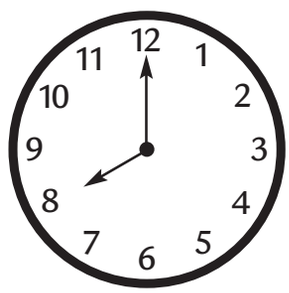

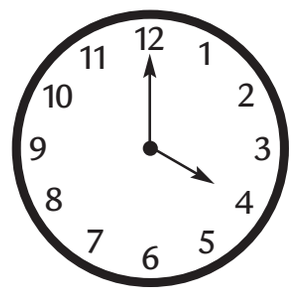

16.00

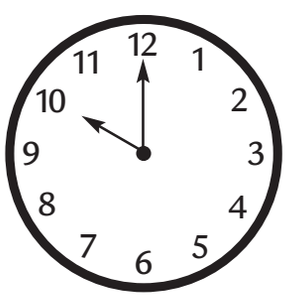

10.00

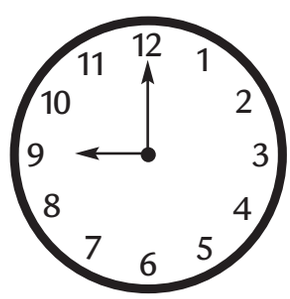

14.00

Kontext 1B · Kopimappe · Bestillingsnr.: 9024113 · © forlag Malling Beck

NAVN KLASSE

Hvor mange timer er der gået?

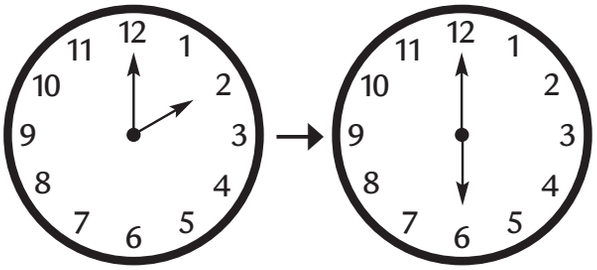

2.00 → 6.00

_____ timer

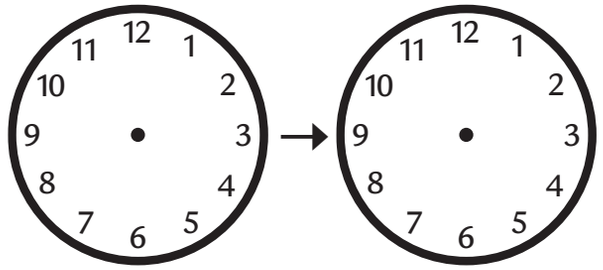

8.00 → 13.00

_____ timer

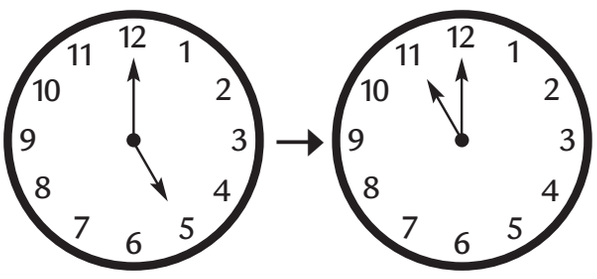

_____ timer

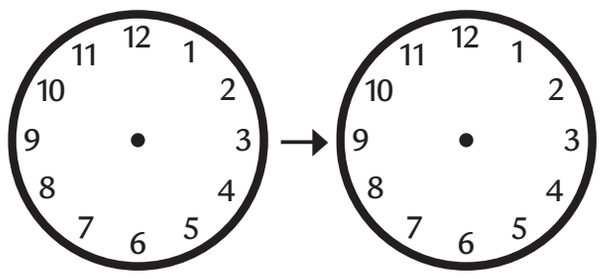

10.00 → 17.00

_____ timer

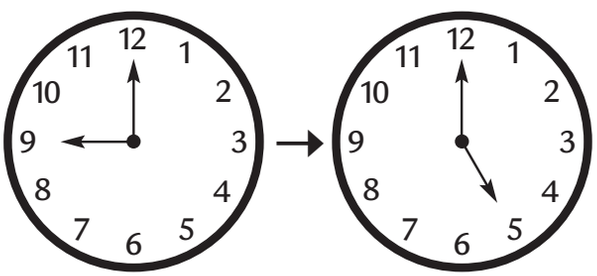

_____ timer

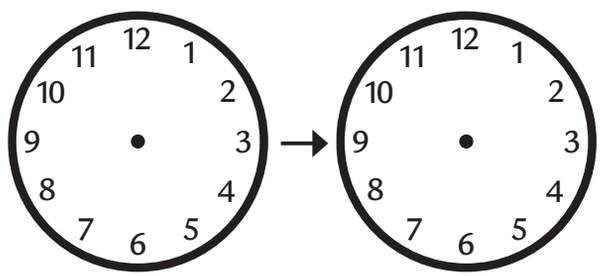

3.00 → 22.00

_____ timer

Kontext 1B · Kopimappe · Bestillingsnr.: 9024113 · © forlag Malling Beck