Tegn cirkler og rum

60

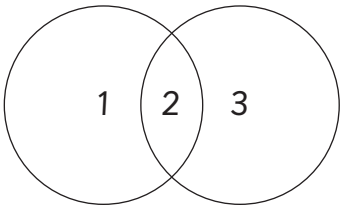

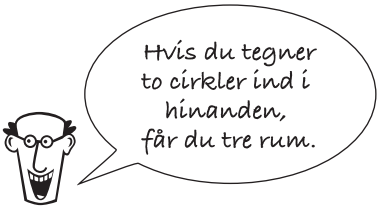

1 Tegn tre cirkler med fem rum.

2 Tegn fire cirkler med syv rum.

3 Undersøg om fire cirkler kan blive til 13 rum. Lav opgaven på et andet papir.

4 Lav en cirkel- og rumopgave til en af de andre.

5

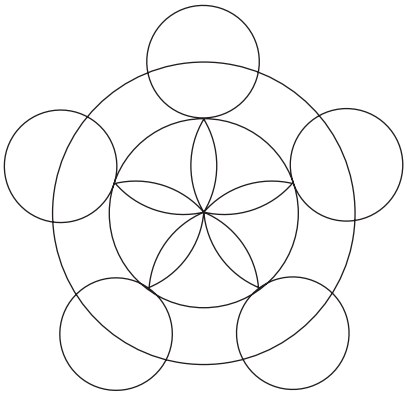

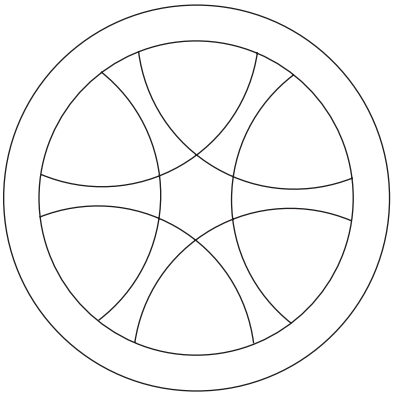

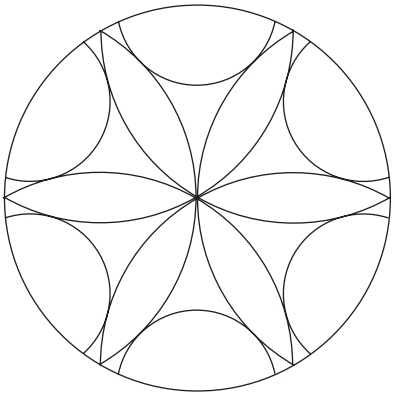

Farv et mønster.

NAVN KLASSE

Kontext 3A · Kopimappe · Bestillingsnr.: 9024303 · © forlag Malling Beck

Passeren

61

1

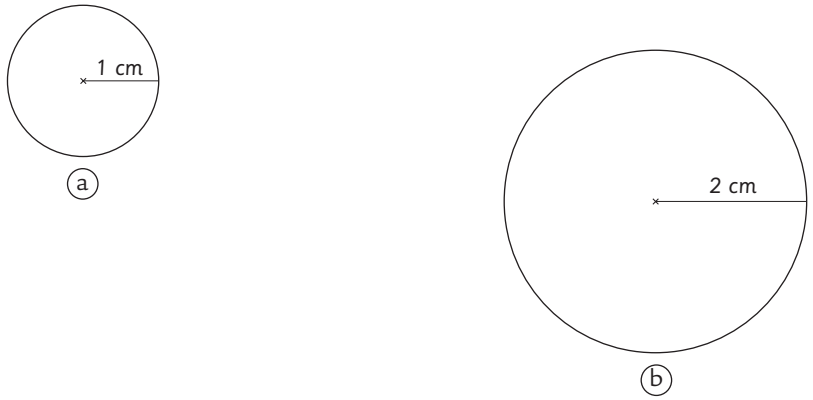

Tegn en større cirkel end ⓐ. Tegn en større cirkel end ⓑ.

2 *Tegn fire cirkler. Afstanden mellem passerbenene skal være 1 cm, 2 cm, 3 cm og 4 cm.*

3

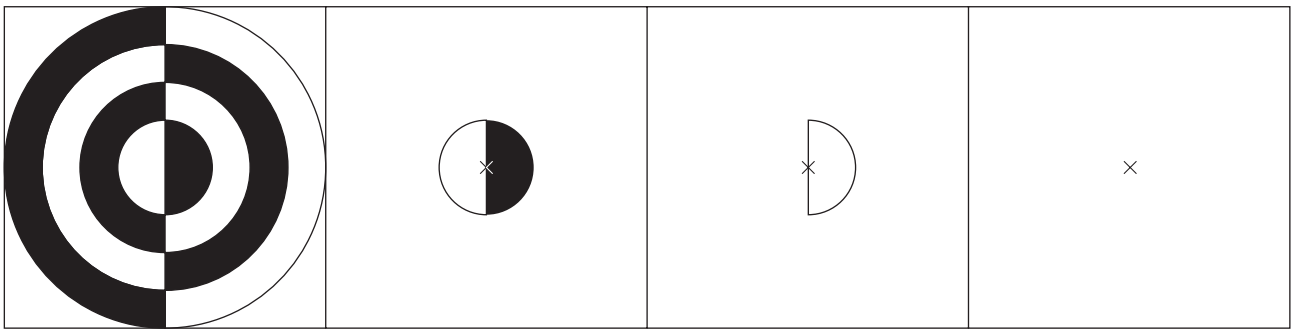

Gør cirkelmønstret færdigt.

Kontext 3A · Kopimappe · Bestillingsnr.: 9024303 · © forlag Malling Beck

NAVN KLASSE

Skyd med fire pile

62

1 *Sæt pile eller udregn.*

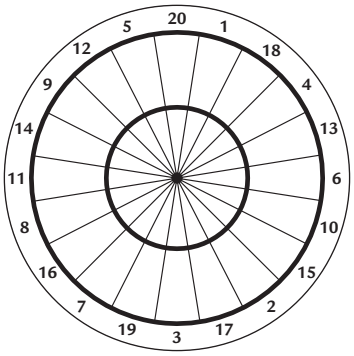

64

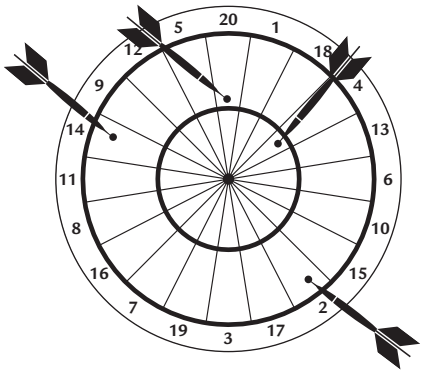

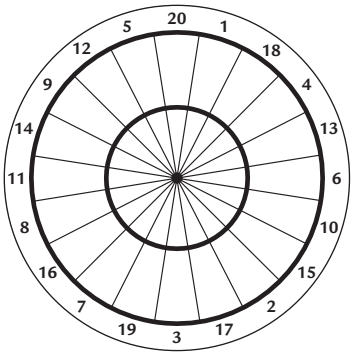

82

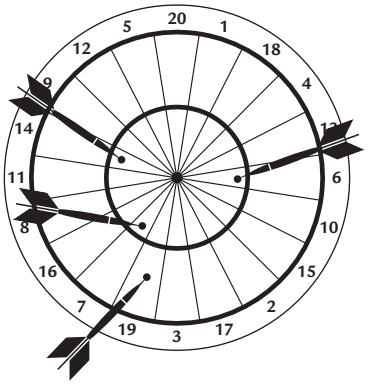

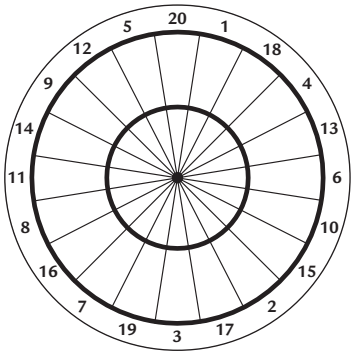

110

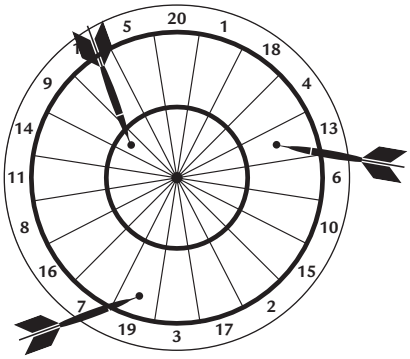

2

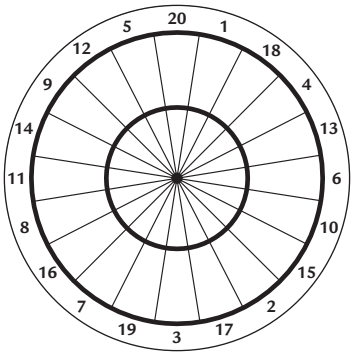

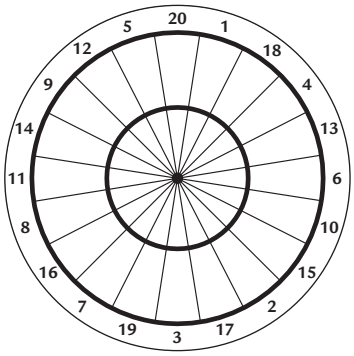

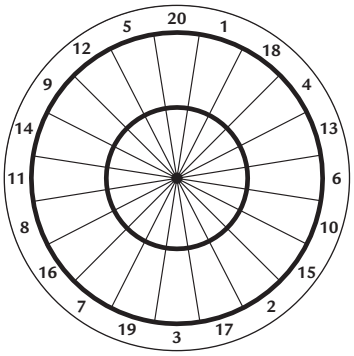

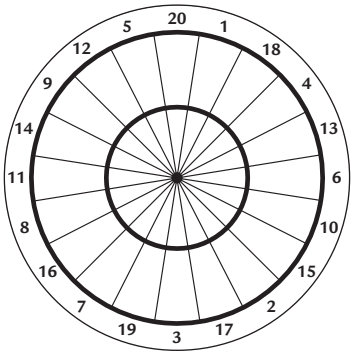

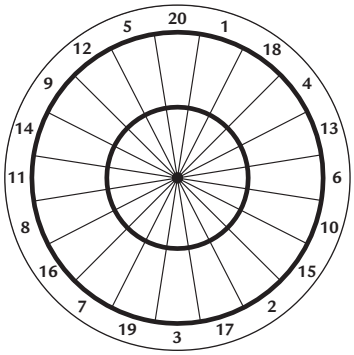

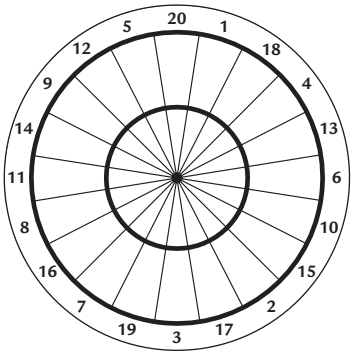

Tegn selv pile og skriv resultatet.

Kontext 3A · Kopimappe · Bestillingsnr.: 9024303 · © forlag Malling Beck

NAVN KLASSE

Byg figurer

63

1

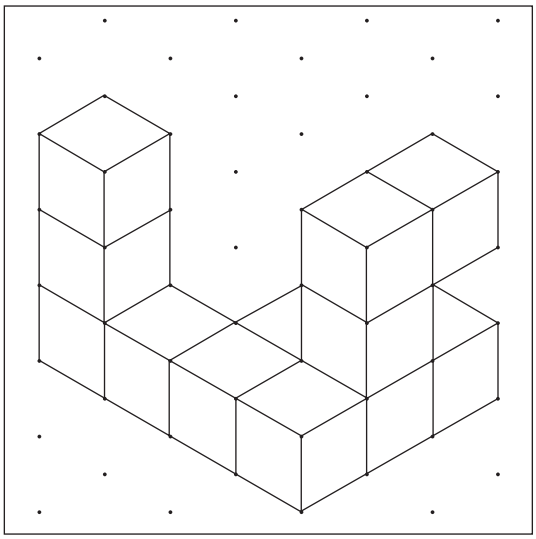

Byg figuren med centicubes. Tegn den set forfra, oppefra og fra siden.

2 *Byg eller tegn til en anden.*

Kontext 3A · Kopimappe · Bestillingsnr.: 9024303 · © forlag Malling Beck

NAVN KLASSE

Kuber i kasser

64

1

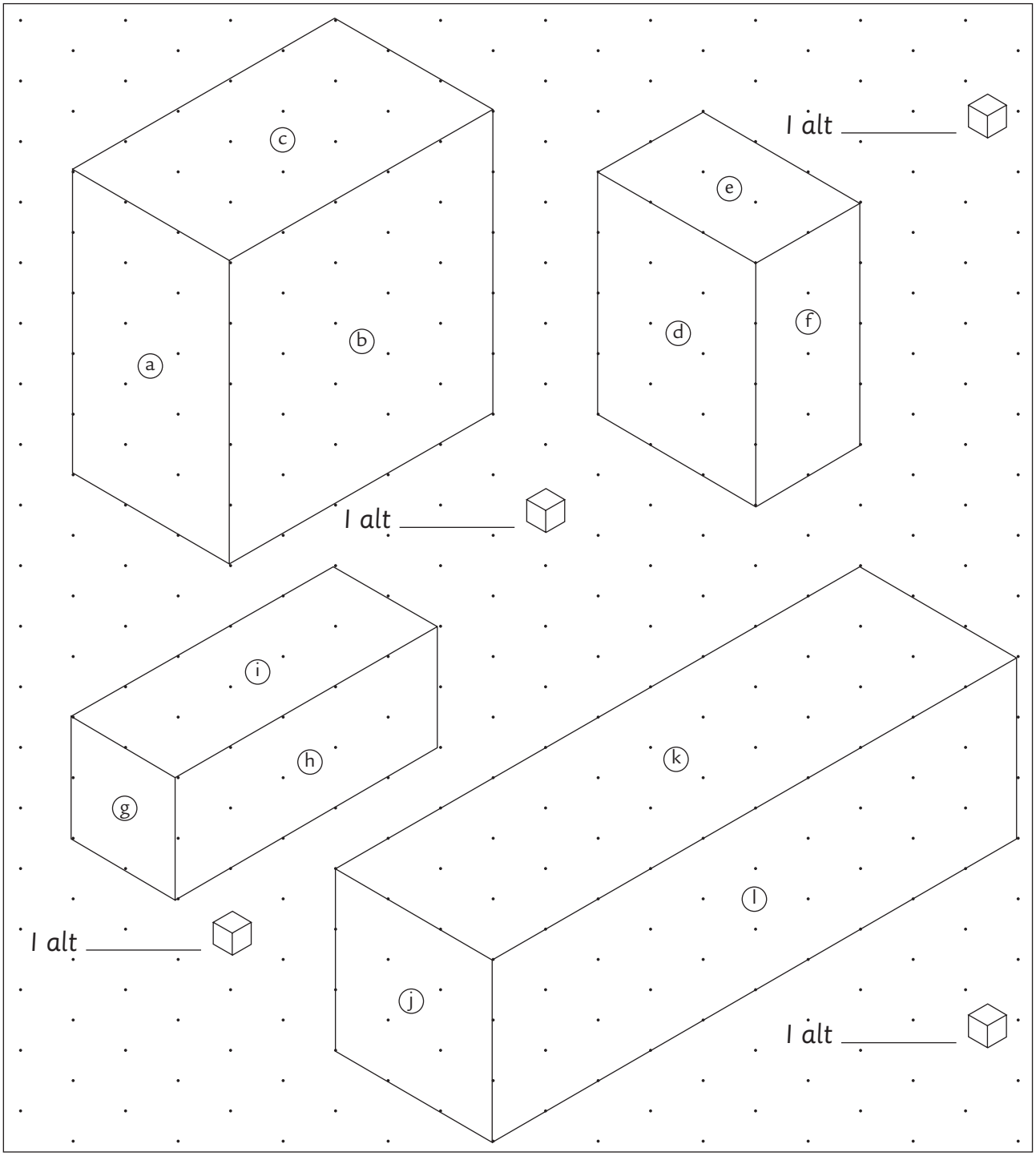

Hvor mange kuber kan der være i kasserne?

2 *Find arealet af siderne*

ⓐ _____ cm^2	ⓓ _____ cm^2	ⓖ _____ cm^2	ⓙ _____ cm^2
ⓑ _____ cm^2	ⓔ _____ cm^2	ⓗ _____ cm^2	ⓚ _____ cm^2
ⓒ _____ cm^2	ⓕ _____ cm^2	ⓘ _____ cm^2	ⓛ _____ cm^2

NAVN KLASSE

Kontext 3A · Kopimappe · Bestillingsnr.: 9024303 · © forlag Malling Beck

Rumlige figurer

1

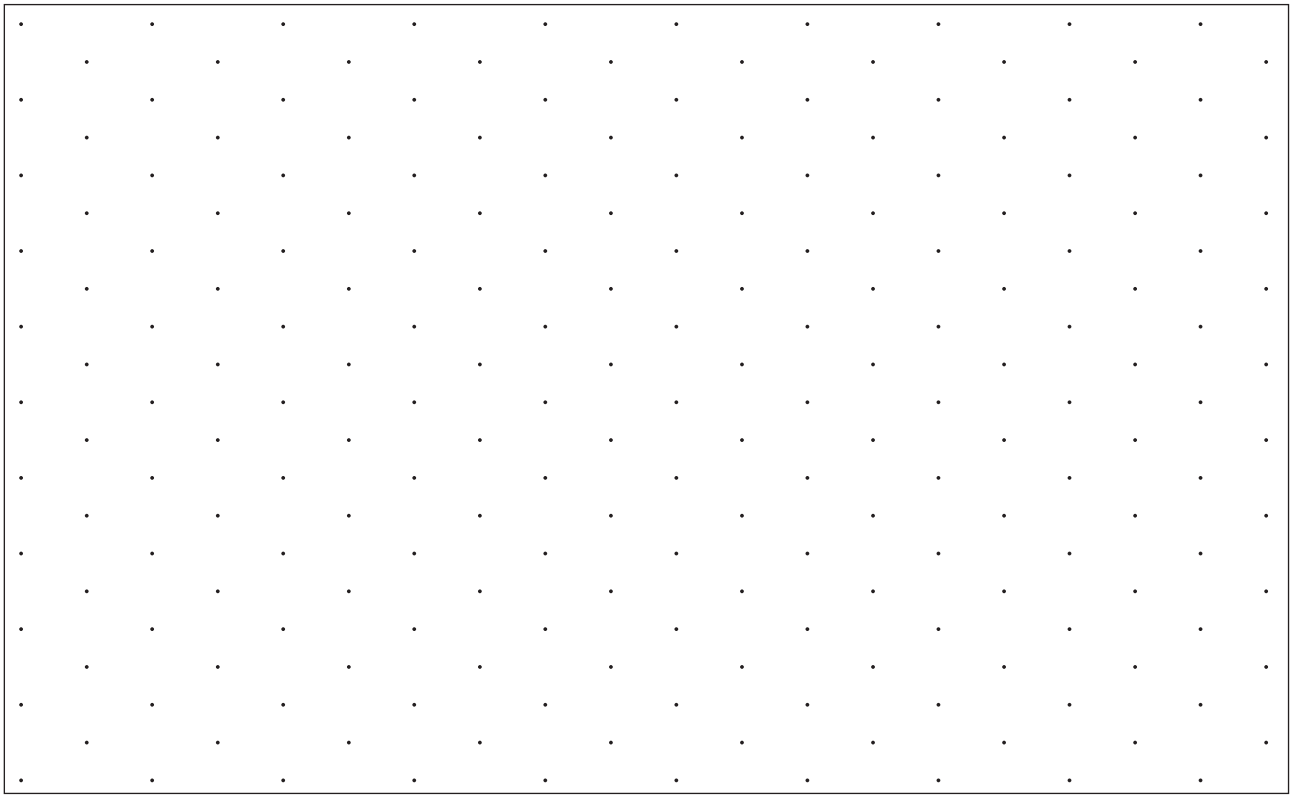

Tegn tre forskellige terninger og skriv, hvor store de er.

I alt _____ 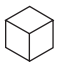

I alt _____ 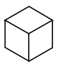

I alt _____ 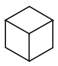

2

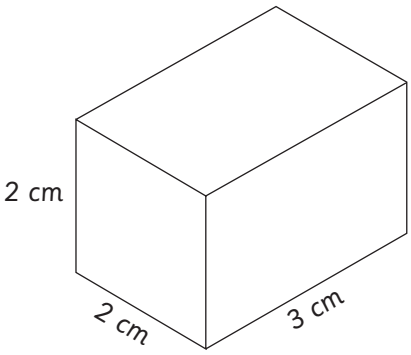

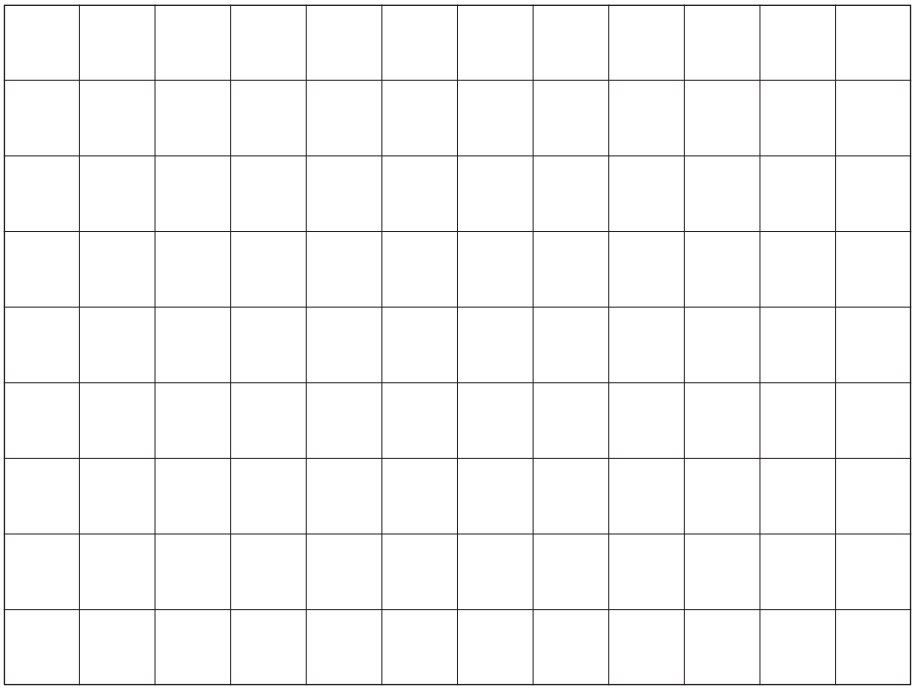

Tegn en udfoldning af kassen.

Kontext 3A · Kopimappe · Bestillingsnr.: 9024303 · © forlag Malling Beck

NAVN KLASSE

Mønstre

66

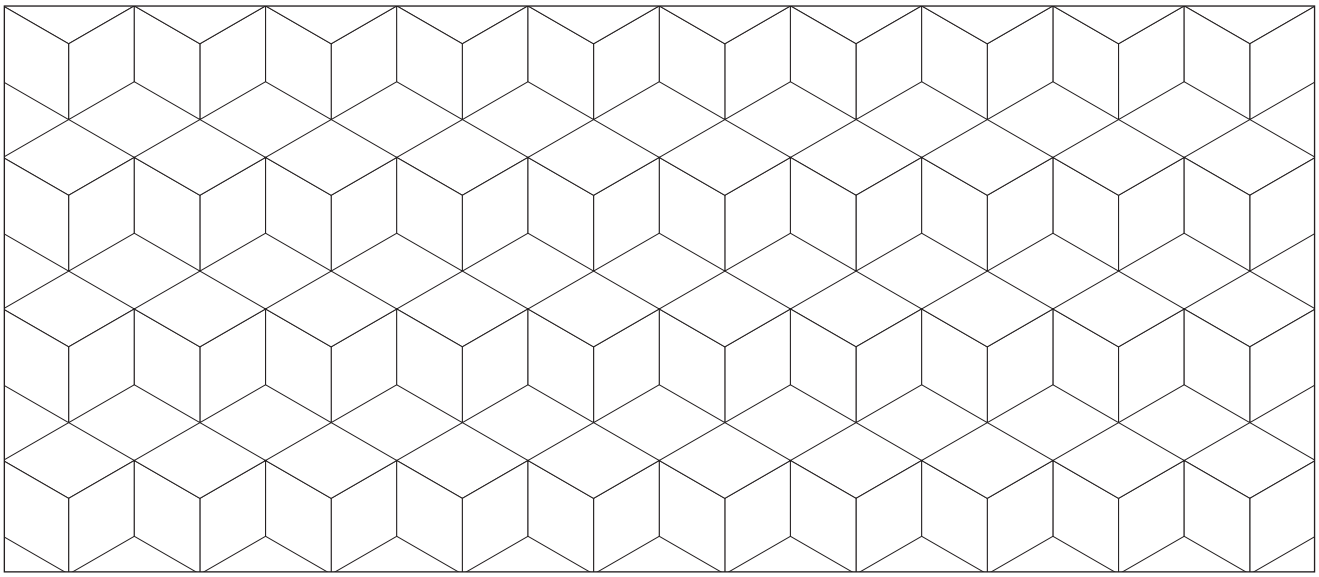

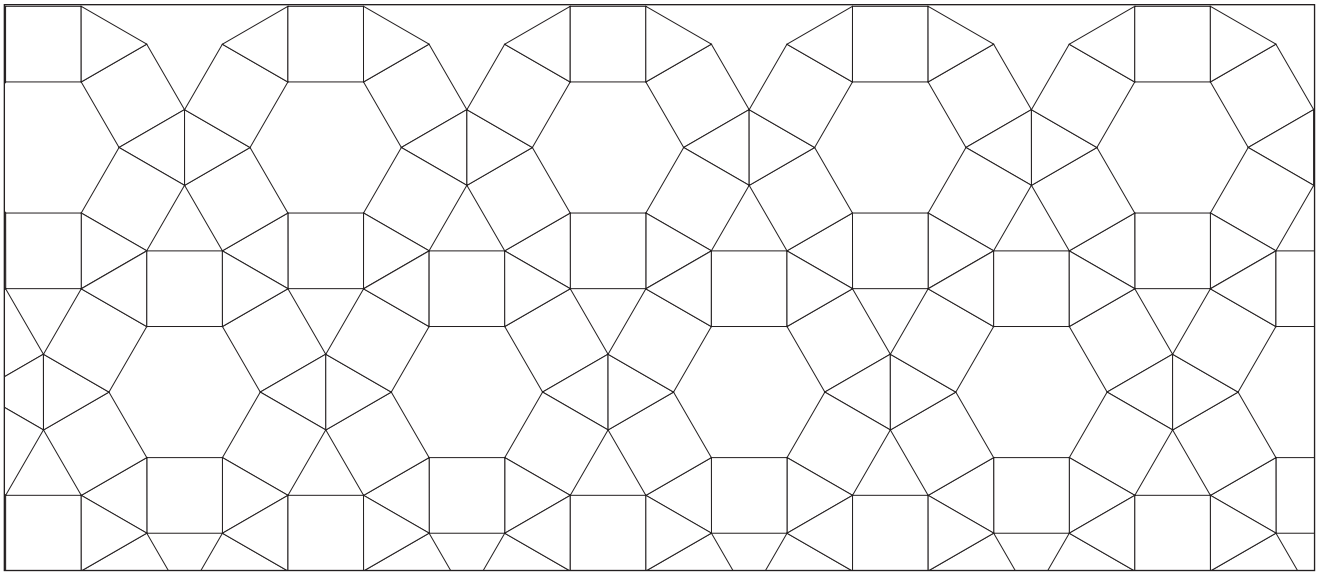

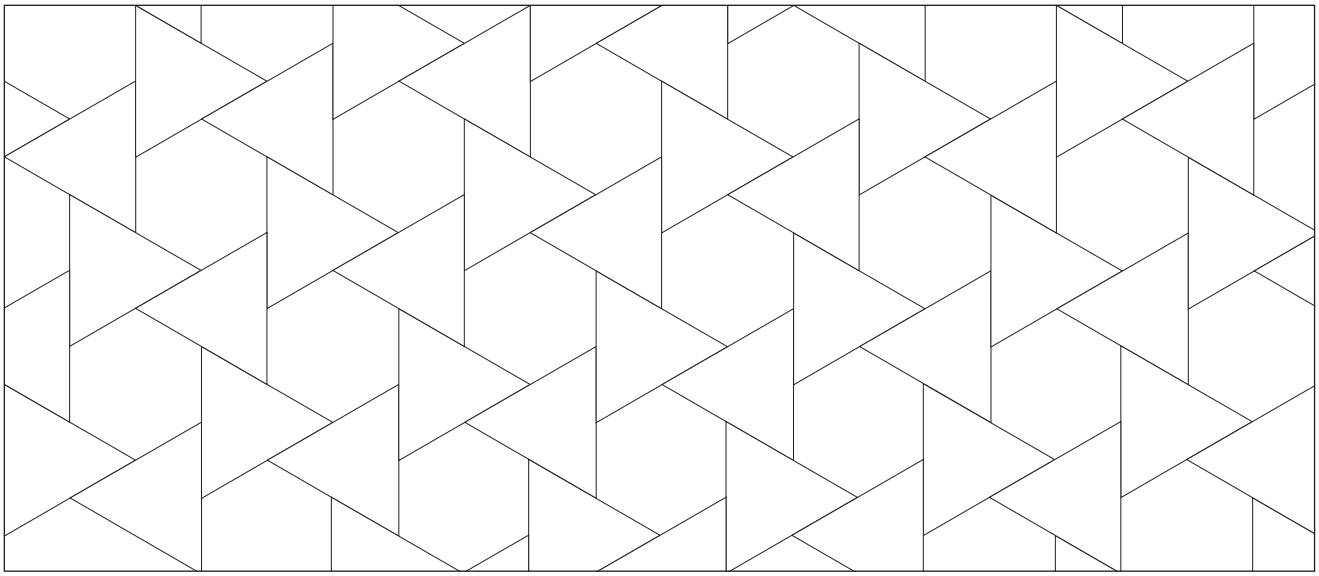

Farv dit eget mønster.

Kontext 3A · Kopimappe · Bestillingsnr.: 9024303 · © forlag Malling Beck

NAVN KLASSE