# 3.

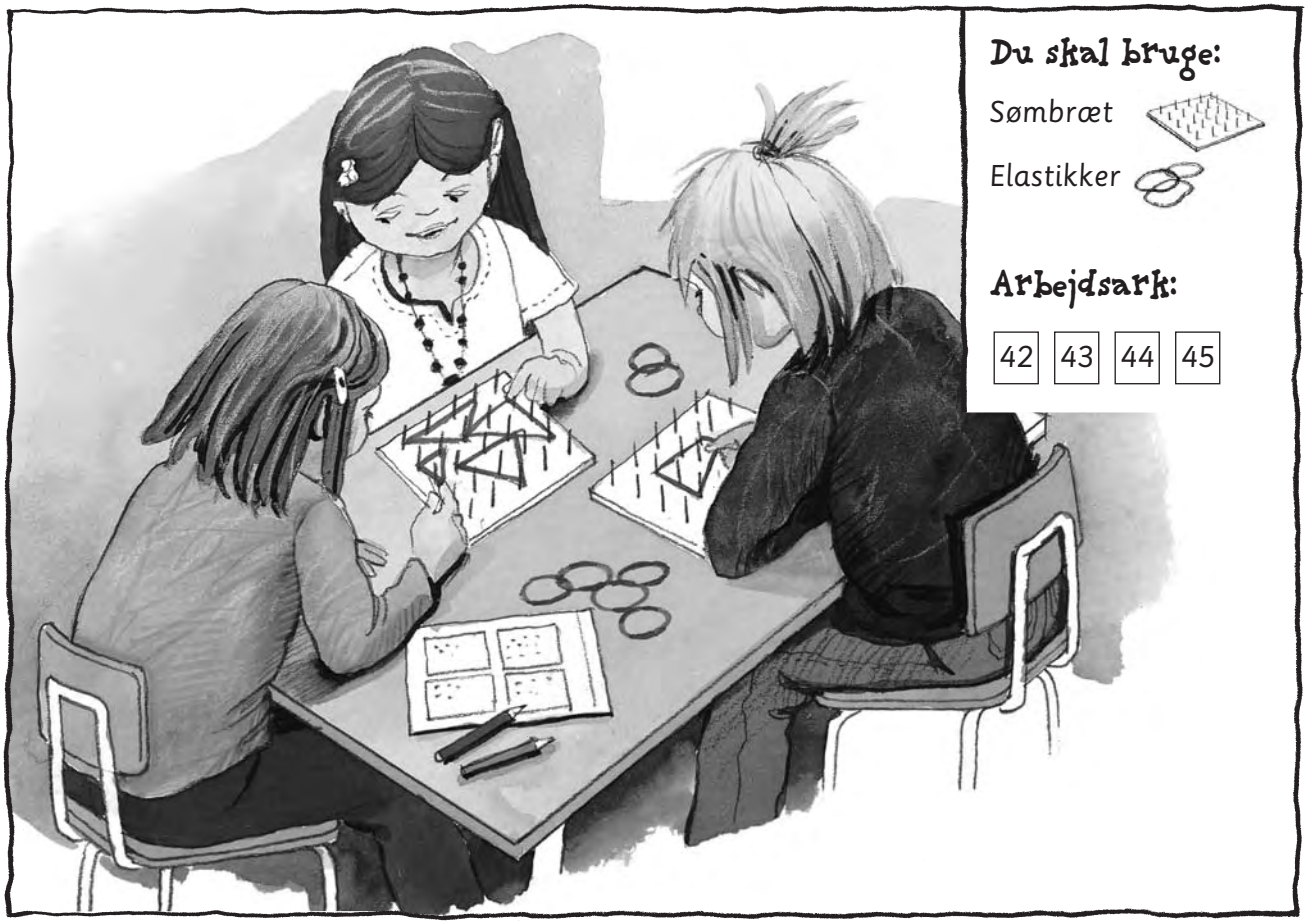

BYG FIGURER PÅ SØMBRÆT

**Du skal bruge:**

Sømbræt

Elastikker

**Arbejdsark:**

42 43 44 45

## 12 forskellige trekanter

*Lav 12 forskellige trekanter på et sømbræt.*
*Tegn dem på arbejdsark 42.*

## Figurer med mange kanter

*Lav en sekskant på arbejdsark 43. Fortsæt med at lave mange kanter.*
*Hvor mange kanter har den figur med flest kanter?*

## Hvor mange trekanter og kvadrater?

*Hvor mange trekanter og kvadrater kan du lave på arbejdsark 44 og 45?*

Kontext 3A · Kopimappe · Bestillingsnr.: 9024303 · © forlag Malling Beck

# 3. Byg figurer på sømbræt

42

*Lav denne trekant på sømbræt.*

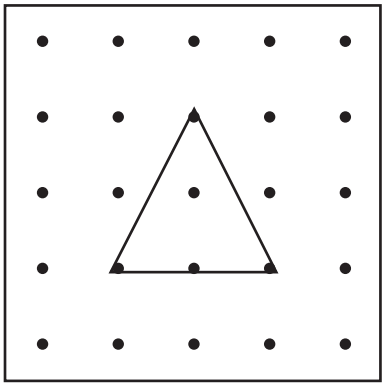

*Lav den om ved at løfte elastikken fri af ét søm ad gangen.*

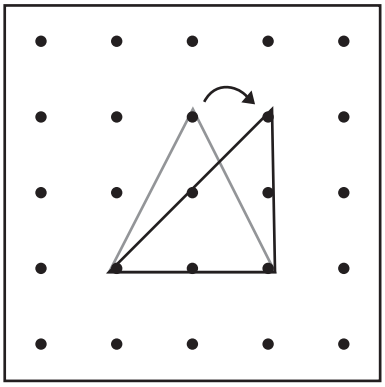

*Fortsæt med at bygge forskellige trekanter på denne måde og tegn dem.*

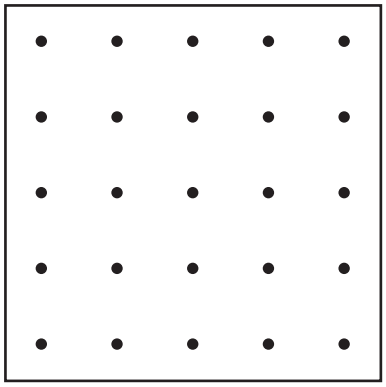

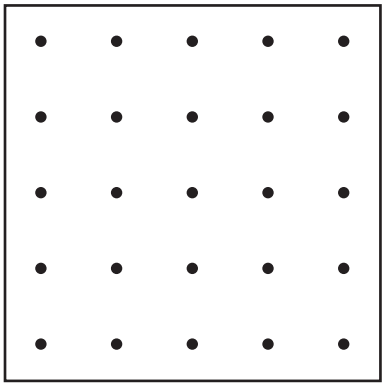

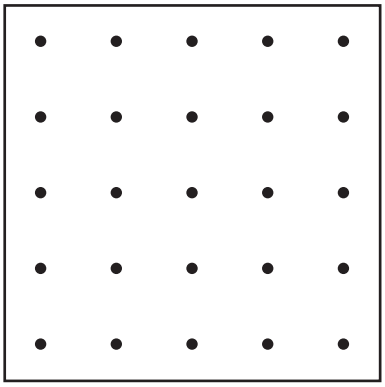

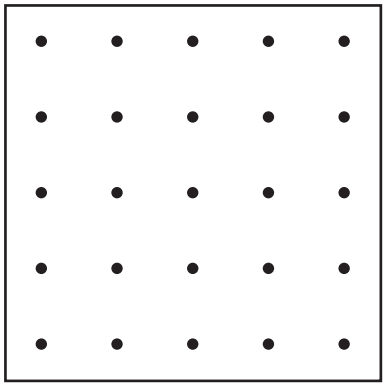

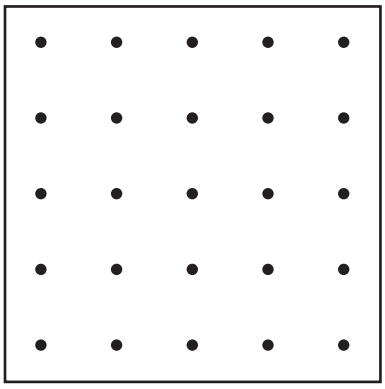

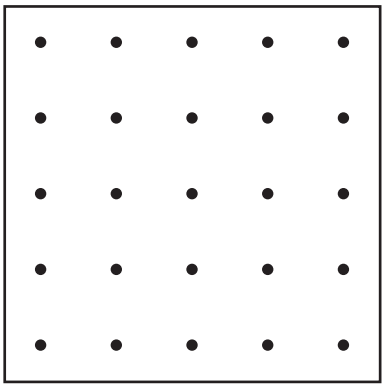

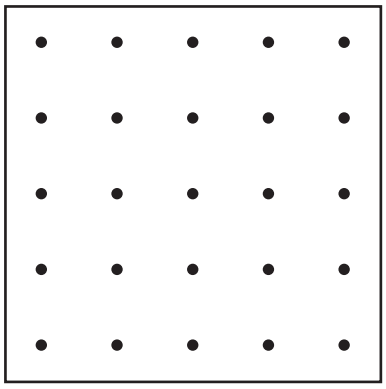

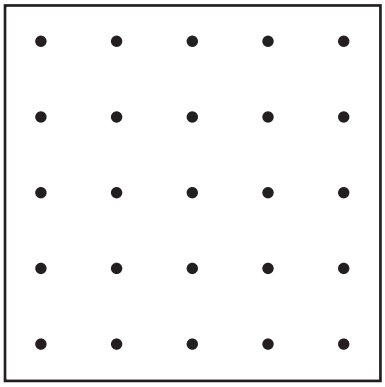

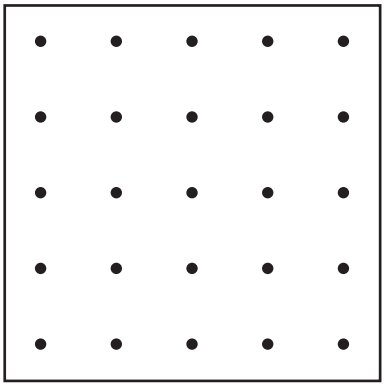

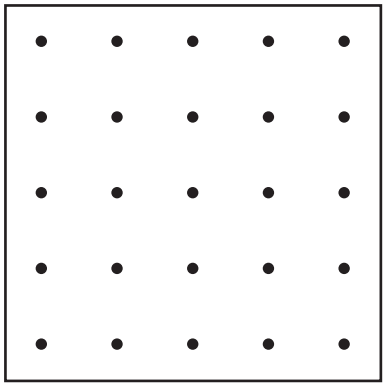

NAVN KLASSE

Kontext 3A · Kopimappe · Bestillingsnr.: 9024303 · © forlag Malling Beck

# 3. Byg figurer på sømbræt

43

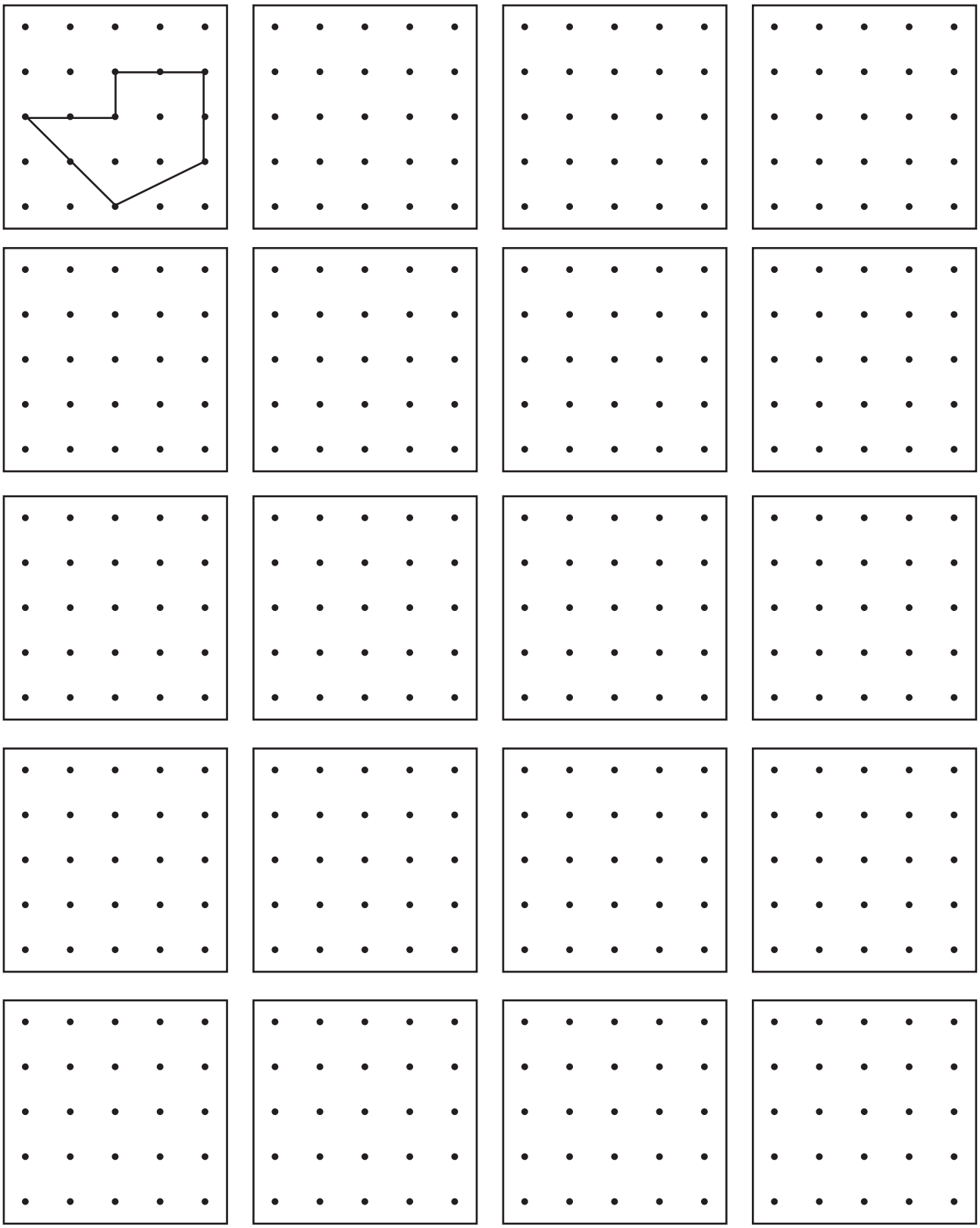

*En sekskant kan bygges sådan på et sømbræt.*
*Fortsæt med at lave en syvkant, en ottekant osv. Tegn figurerne her på arket.*

*Hvor mange kanter har den figur med flest kanter?* _____

NAVN KLASSE

Kontext 3A · Kopimappe · Bestillingsnr.: 9024303 · © forlag Malling Beck

# 3. Byg figurer på sømbræt

44

**1** Fyld sømbrættet med trekanter, som ligger side mod side.
Hvor mange af sådanne trekanter kan du lave på:

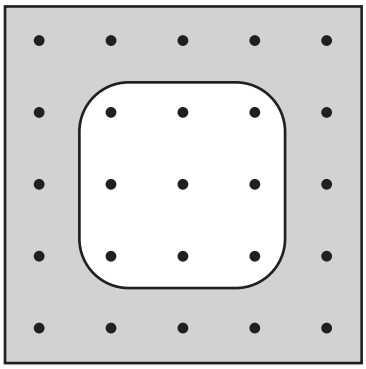

3 x 3 sømbræt

Antal _____

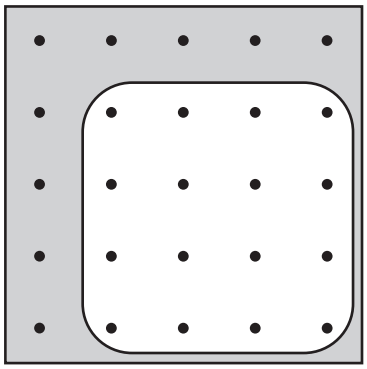

4 x 4 sømbræt

Antal _____

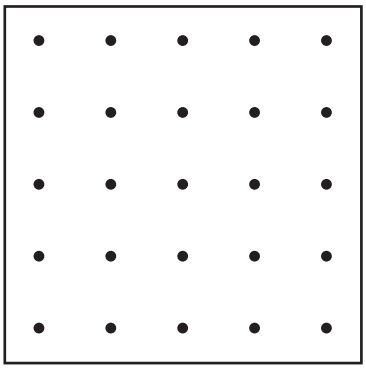

Hele sømbrættet

Antal _____

**2** Hvor mange af disse trekanter kan der være på sømbrættet?

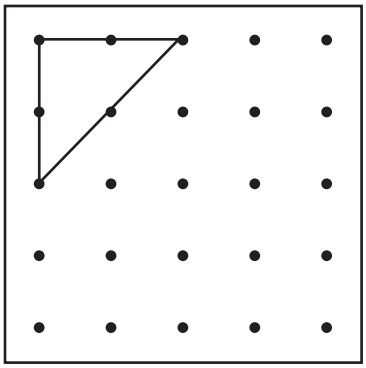

Antal _____

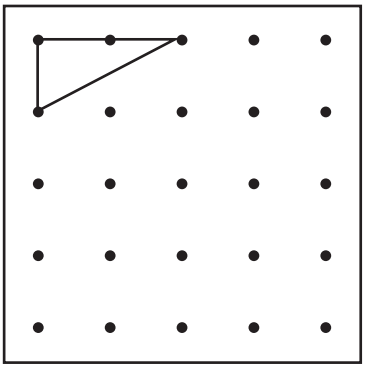

Antal _____

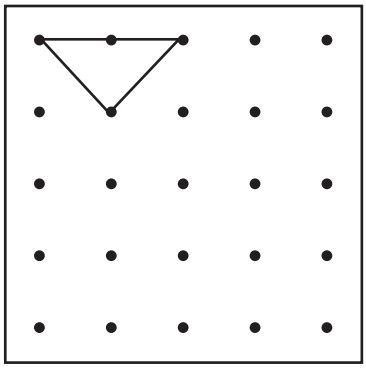

Antal _____

**3** Byg dine egne trekanter. Tegn dem. Hvor mange kan der være af hver slags på sømbrættet, når de skal ligge side mod side?

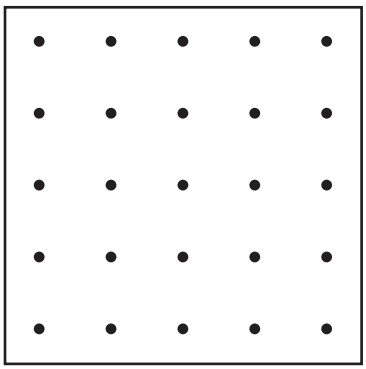

Antal _____

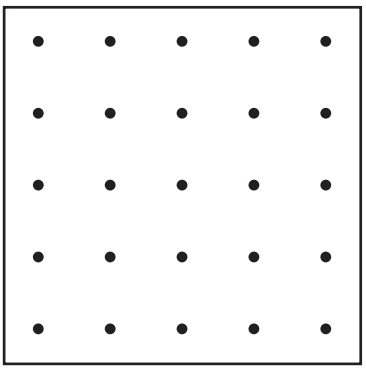

Antal _____

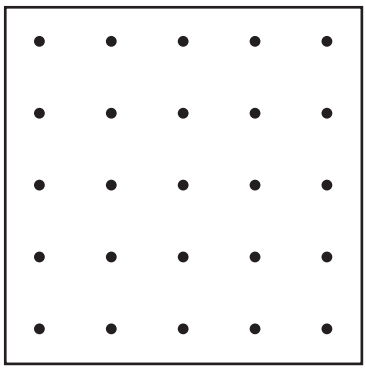

Antal _____

NAVN KLASSE

Kontext 3A · Kopimappe · Bestillingsnr.: 9024303 · © forlag Malling Beck

# 3. Byg figurer på sømbræt

45

*Byg så mange forskellige kvadrater, du kan, på:*

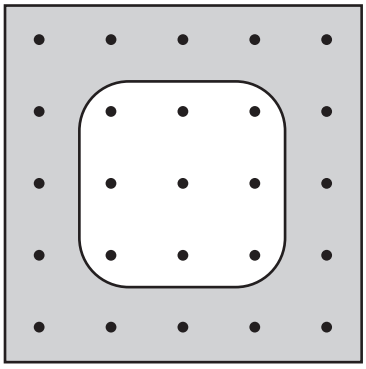

3 x 3 sømbræt

Antal forskellige ☐ _____

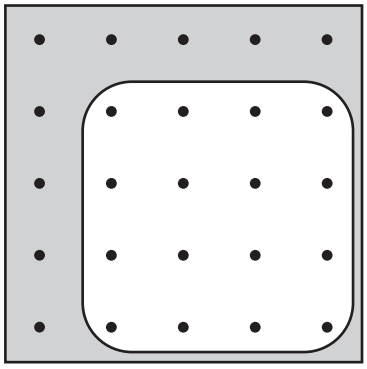

4 x 4 sømbræt

Antal forskellige ☐ _____

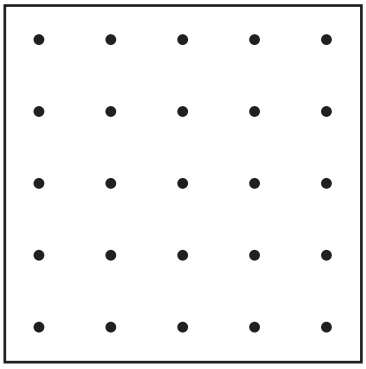

Hele sømbrættet

Antal forskellige ☐ _____

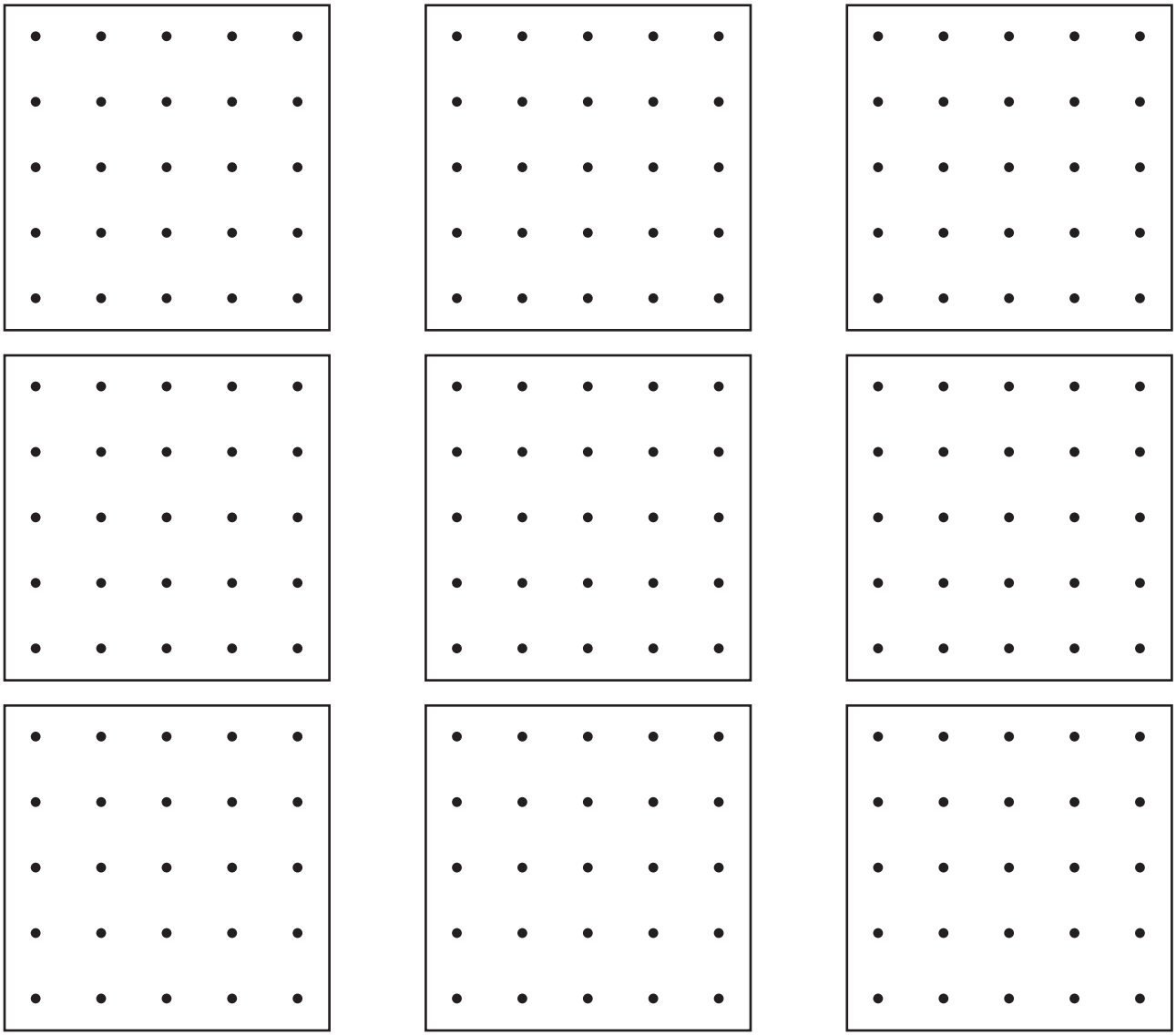

*Tegn de forskellige kvadrater. Få mere papir, hvis du har brug for det.*

Kontext 3A · Kopimappe · Bestillingsnr.: 9024303 · © forlag Malling Beck

NAVN KLASSE