Hele, halve og kvarte figurer 1

130

1 *Her ser du det hele. Tegn det halve og det kvarte.*

Det hele	Det halve	Det kvarte
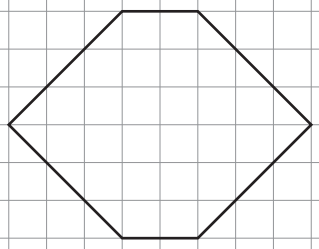		
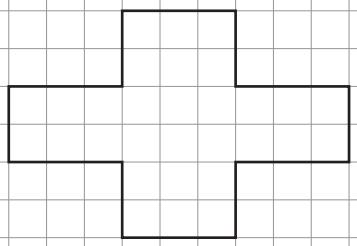		
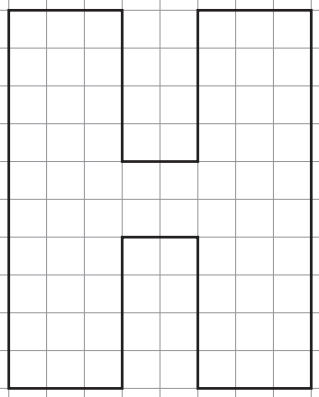		

2

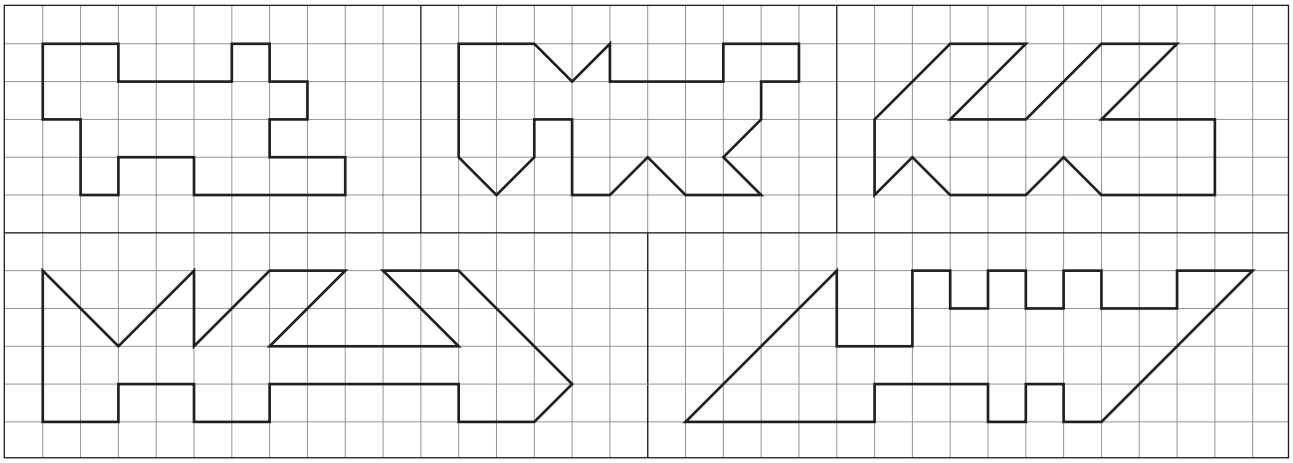

Farv halvdelen af figuren.

Kontext 3B · Kopimappe · Bestillingsnr.: 9024313 · © forlag Malling Beck

NAVN KLASSE

Hele, halve og kvarte figurer 2

1 *Her ser du det halve eller det kvarte. Tegn det hele og det halve eller kvarte.*

Det hele	Det halve	Det kvarte
		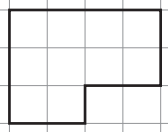
	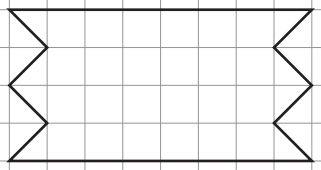	
		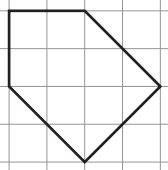

2

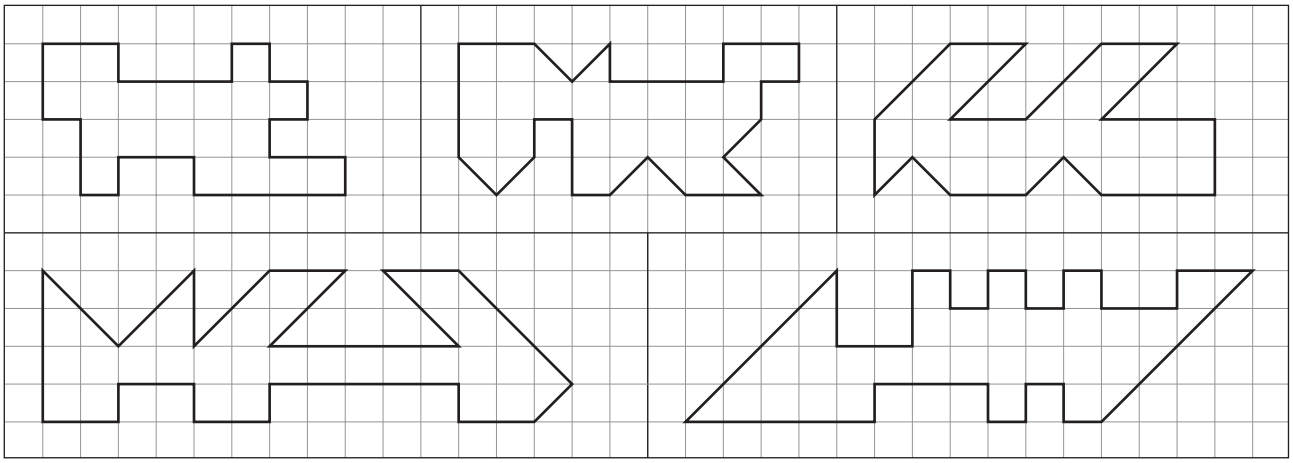

Farv det kvarte af figuren.

NAVN KLASSE

Kontext 3B · Kopimappe · Bestillingsnr.: 9024313 · © forlag Malling Beck

Halve og kvarte

132

1

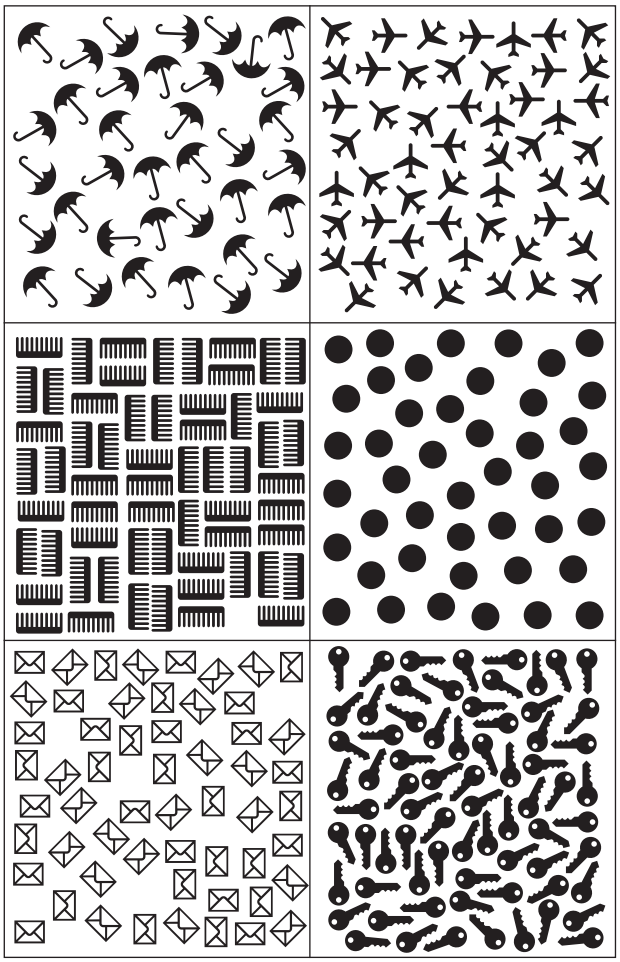

Del i halvdele.

2

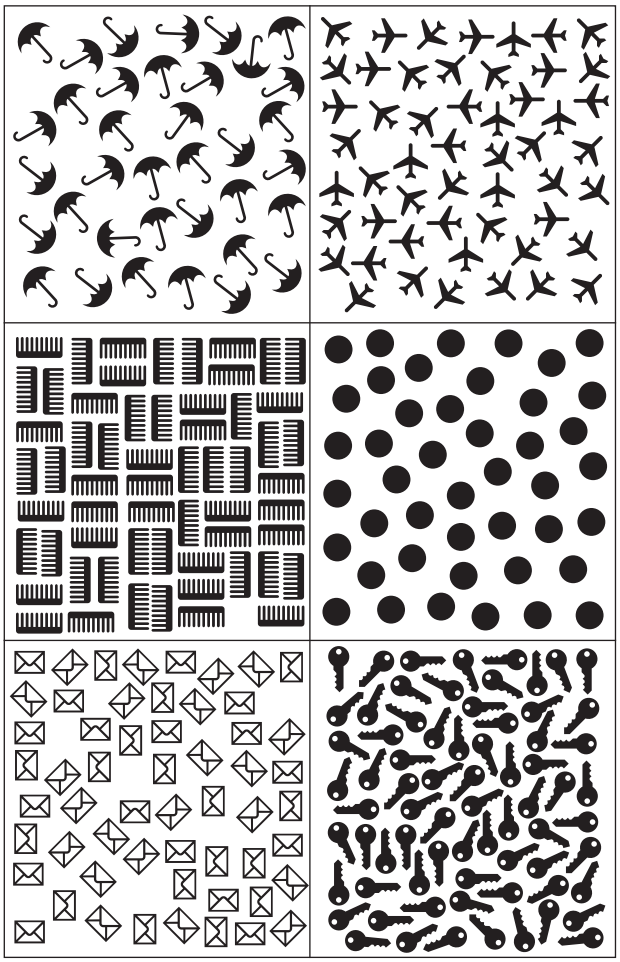

Del i kvarte dele.

3 *Skriv det halve.*

29 kr. → _____ kr. → _____ kr.

33 kr. → _____ kr. → _____ kr.

51 kr. → _____ kr. → _____ kr.

77 kr. → _____ kr. → _____ kr.

99 kr. → _____ kr. → _____ kr.

105 kr. → _____ kr. → _____ kr.

201 kr. → _____ kr. → _____ kr.

189 kr. → _____ kr. → _____ kr.

4 *Skriv det dobbelte.*

19,50 kr. → _____ kr. → _____ kr.

26,50 kr. → _____ kr. → _____ kr.

38,25 kr. → _____ kr. → _____ kr.

44,75 kr. → _____ kr. → _____ kr.

81,25 kr. → _____ kr. → _____ kr.

63,75 kr. → _____ kr. → _____ kr.

100,25 kr. → _____ kr. → _____ kr.

150,75 kr. → _____ kr. → _____ kr.

Kontext 3B · Kopimappe · Bestillingsnr.: 9024313 · © forlag Malling Beck

NAVN KLASSE

En halv på flere måder

1

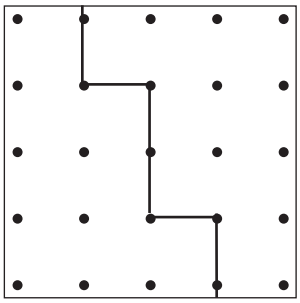

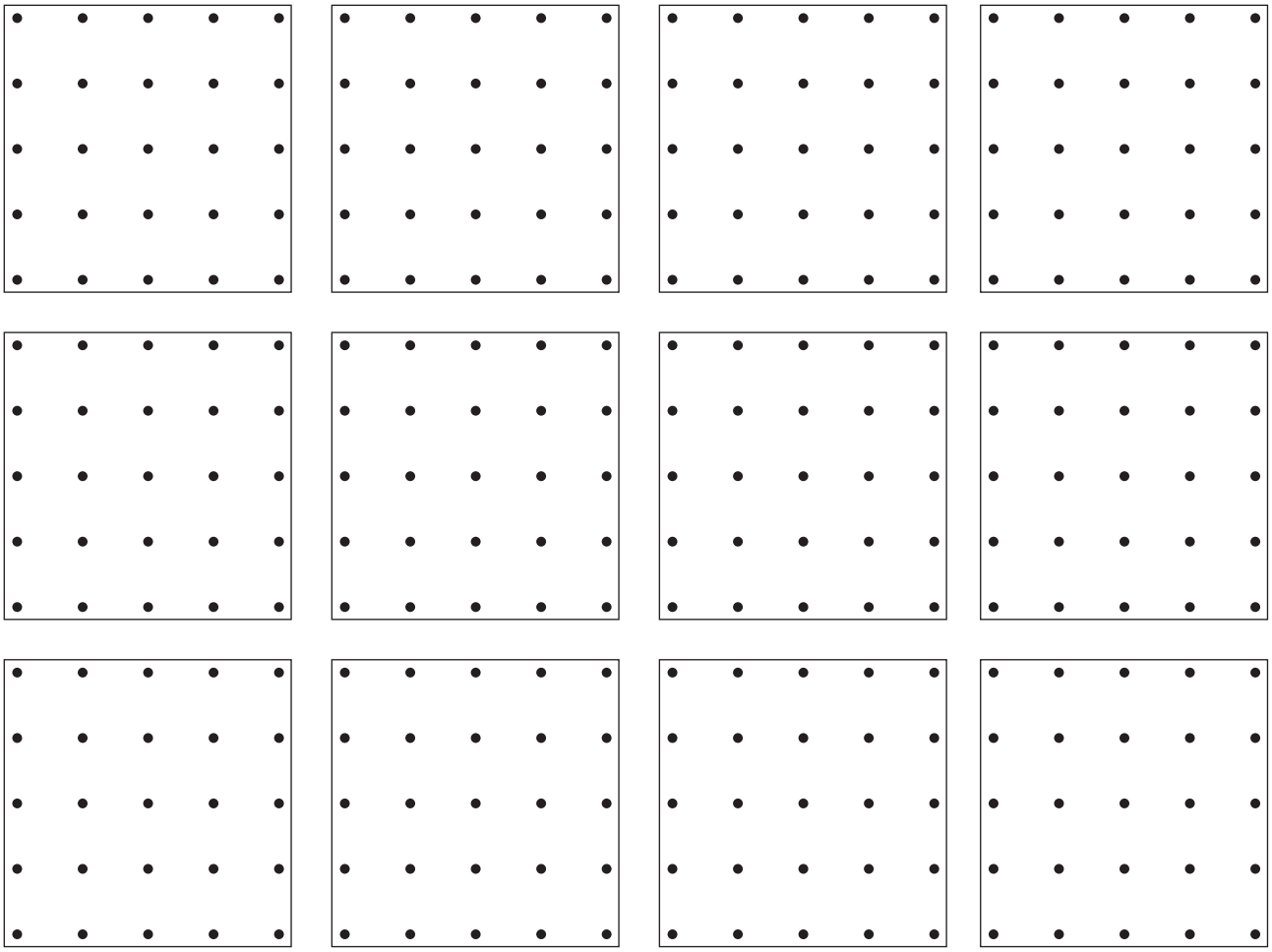

Del sømbrættet i halve på mange forskellige måder.

Eksempel:

2 *Skriv en kort matematikhistorie, hvor en halv og en kvart indgår.*

NAVN KLASSE

Kontext 3B · Kopimappe · Bestillingsnr.: 9024313 · © forlag Malling Beck